WHAT`S THE TIME?

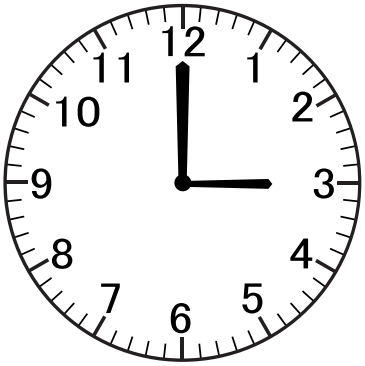

Write the time shown on the analog clocks:

:

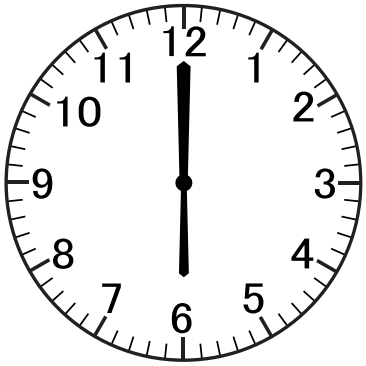

:

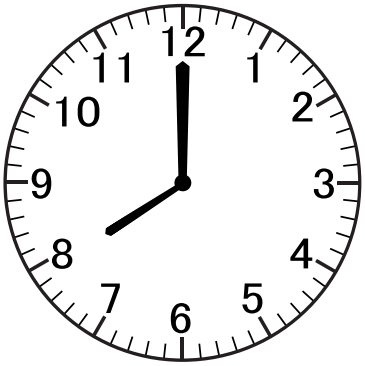

:

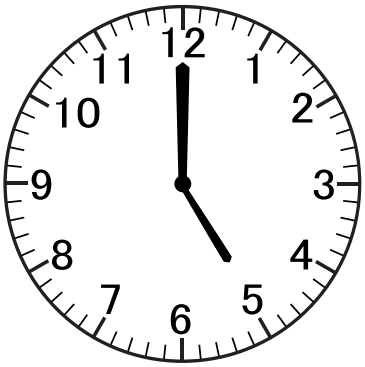

:

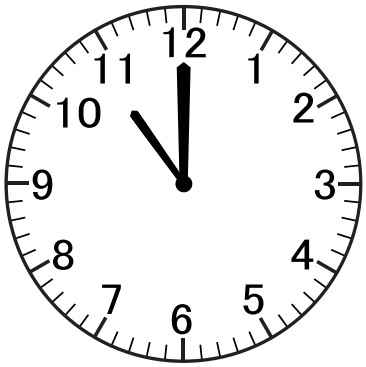

:

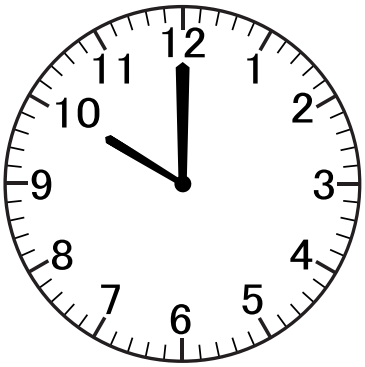

:

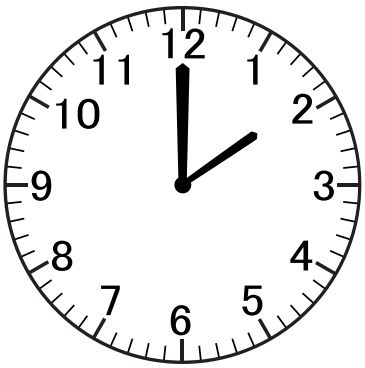

:

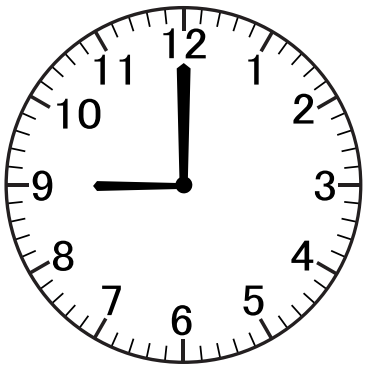

:

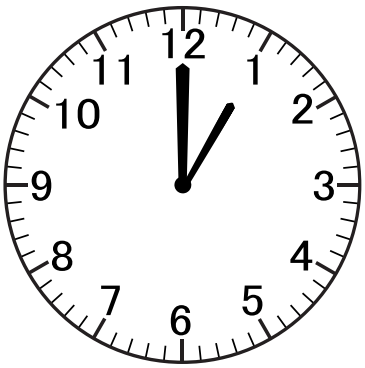

:

WHAT`S THE TIME?

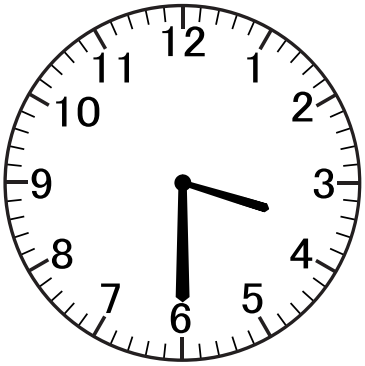

Write the time shown on the analog clocks:

:

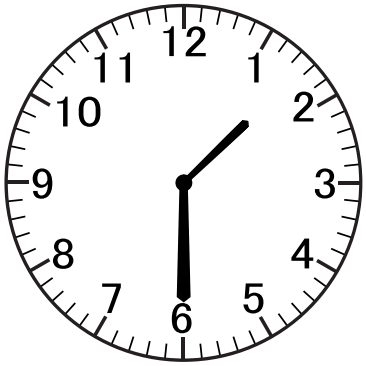

:

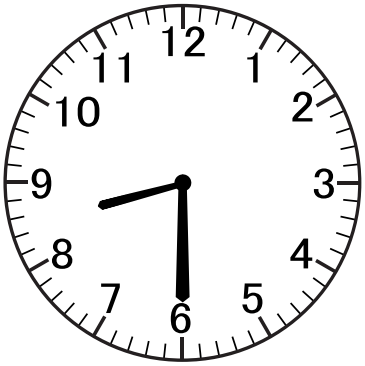

:

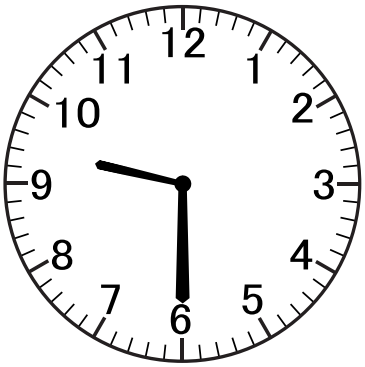

:

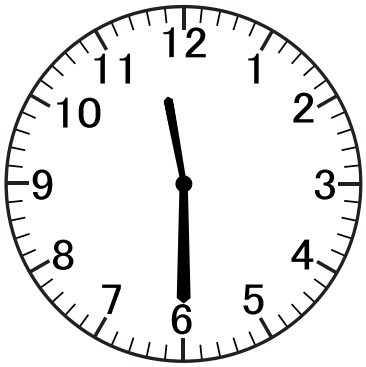

:

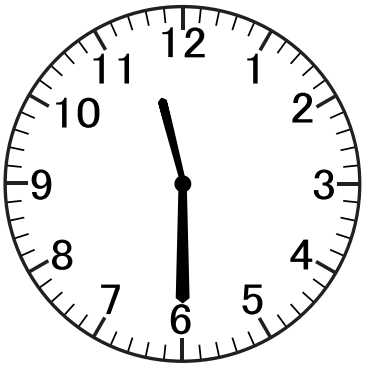

:

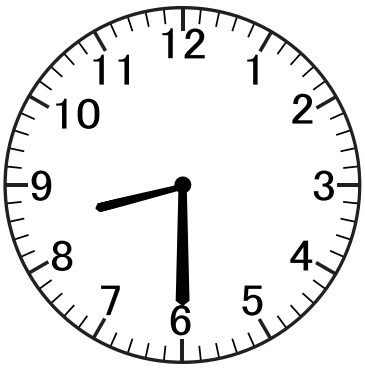

:

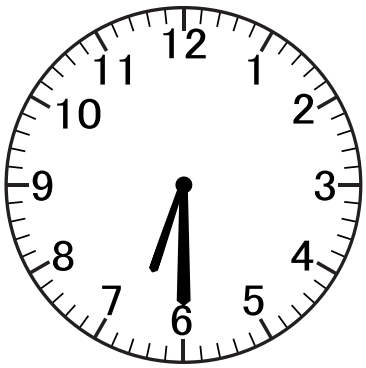

:

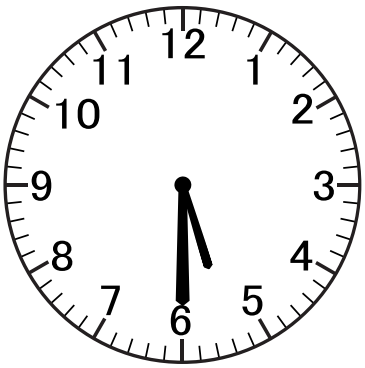

:

WHAT`S THE TIME?

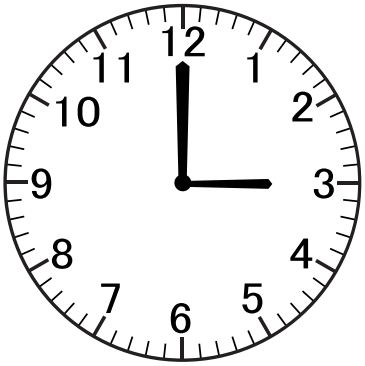

Write the time shown on the analog clocks:

:

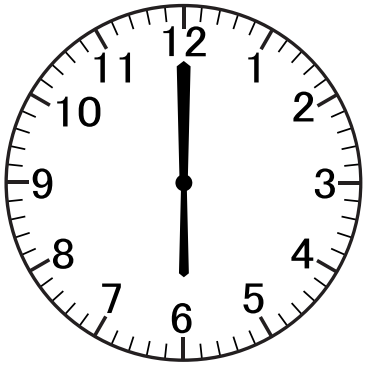

:

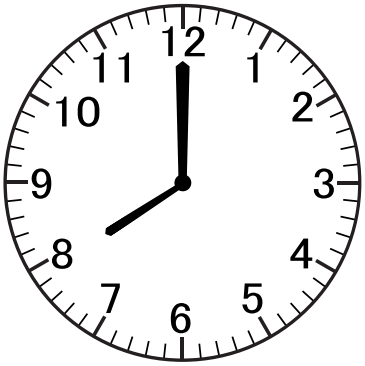

:

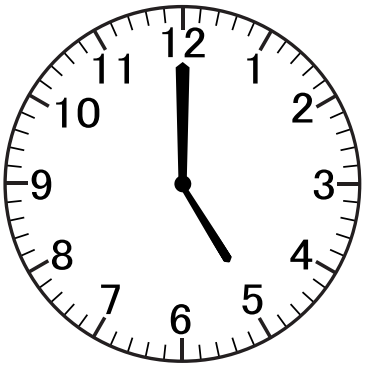

:

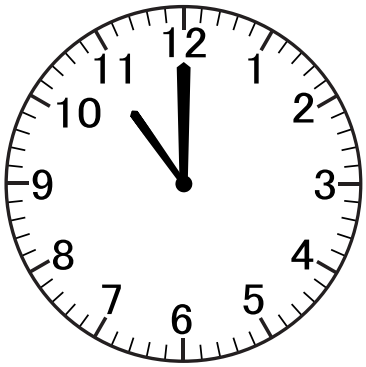

:

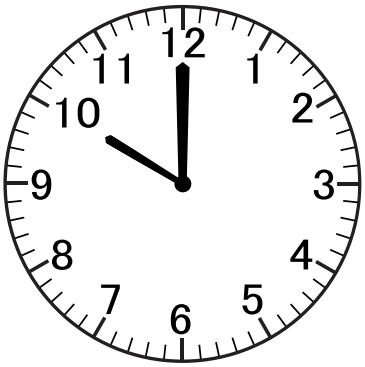

:

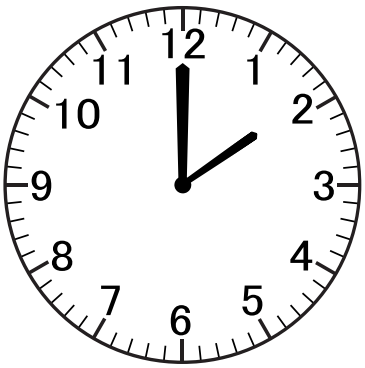

:

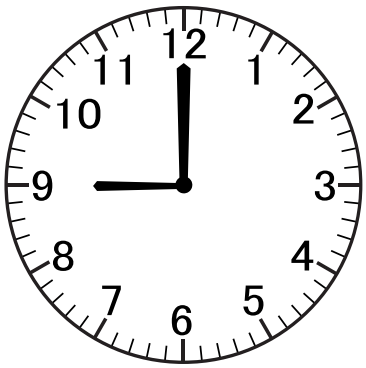

:

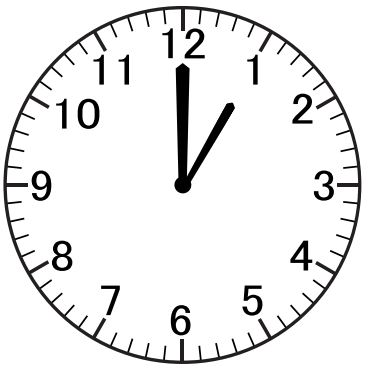

:

WHAT`S THE TIME?

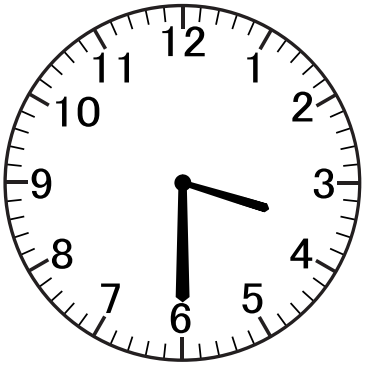

Write the time shown on the analog clocks:

:

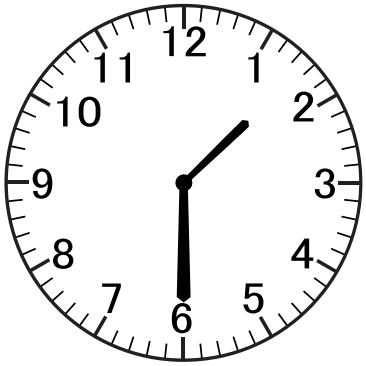

:

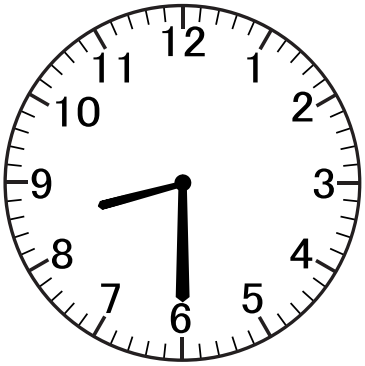

:

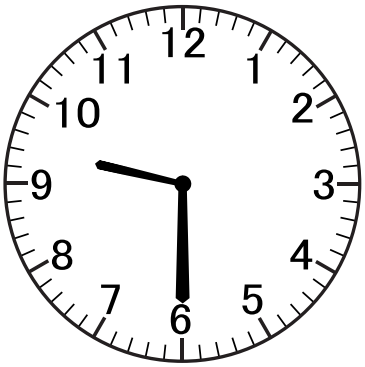

:

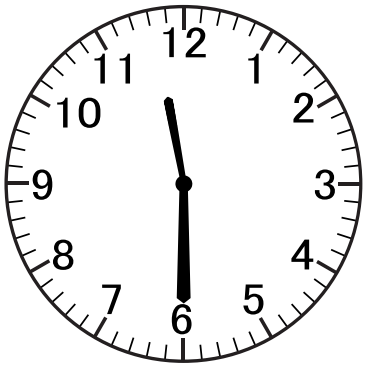

:

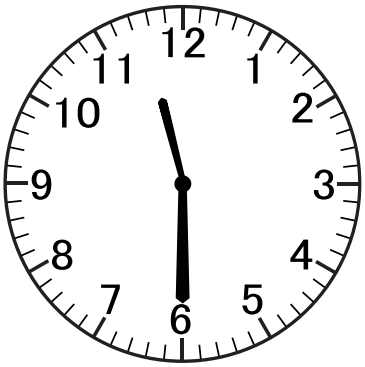

:

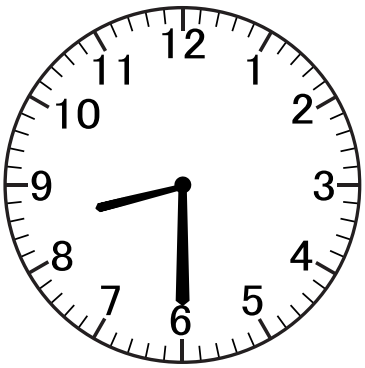

:

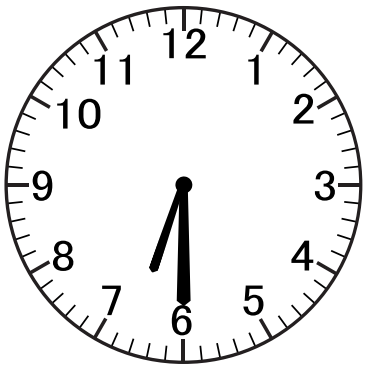

:

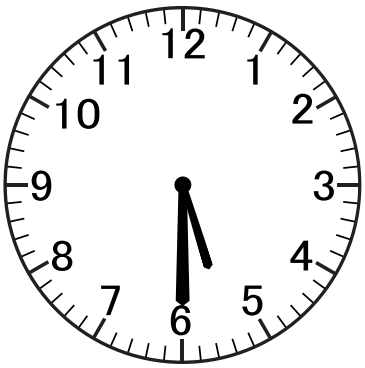

: