Name: Date:

More or Less?

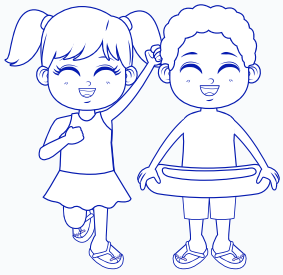

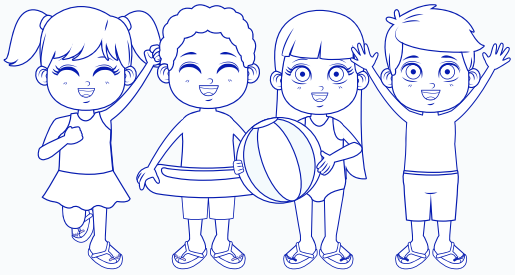

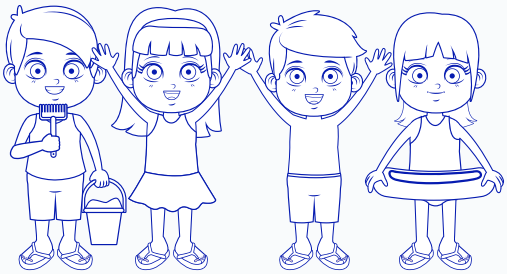

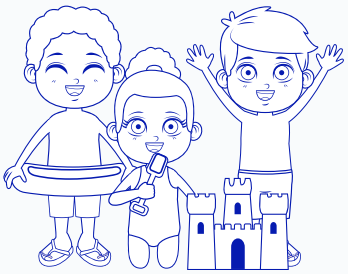

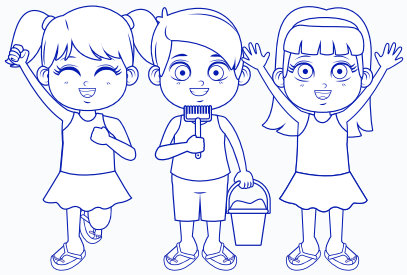

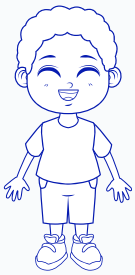

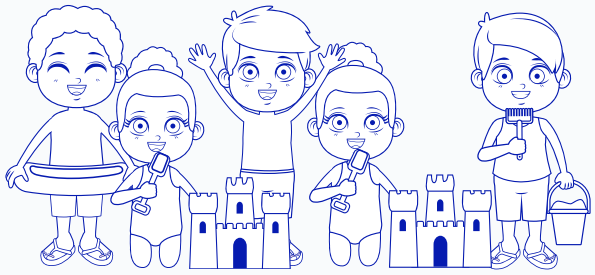

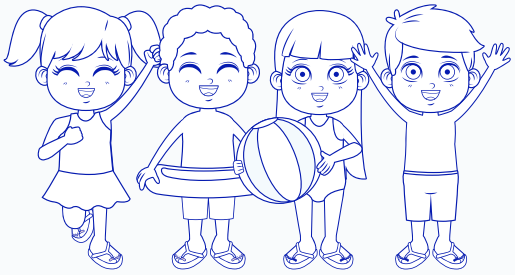

Color or circle the group that has MORE children .
Enjoy this fun counting activity.

Name: Date:

More or Less?

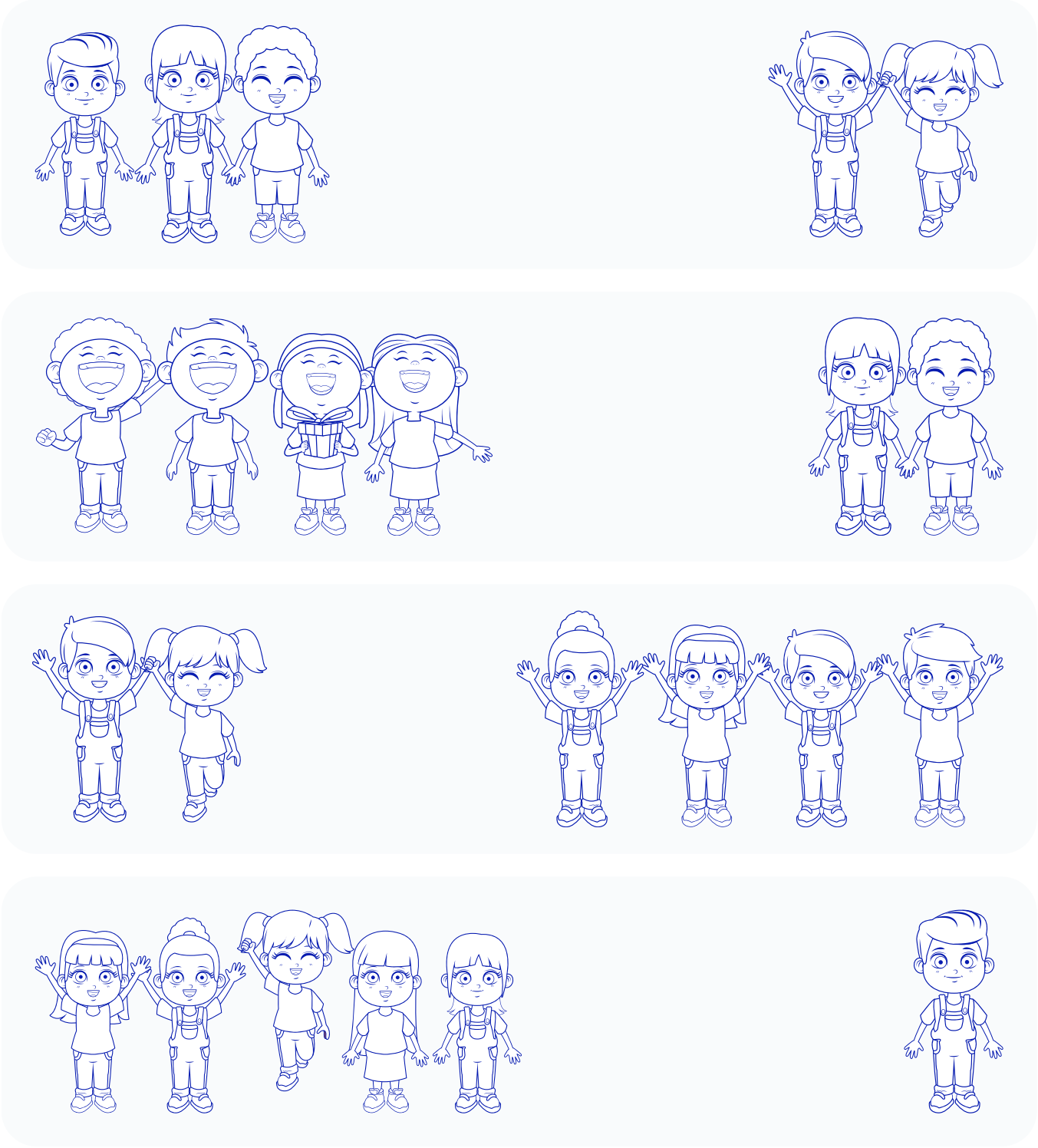

Color or circle the group that has LESS children .
Enjoy this fun counting activity.

Name

Date

MORE OR LESS?

Count the number of fruits then write the correct number on the circle. Compare the two numbers on the circle then choose more or less to complete the sentences.

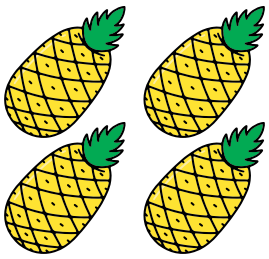

is more / less than

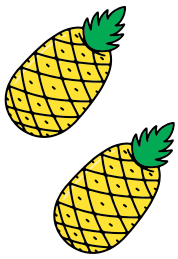

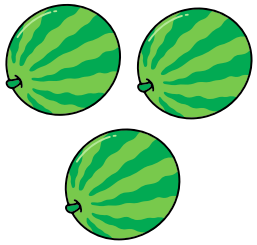

is more / less than

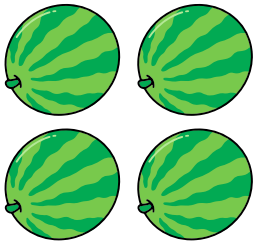

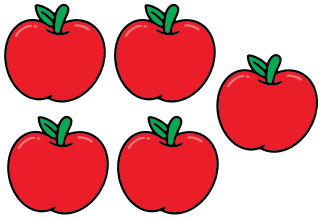

is more / less than

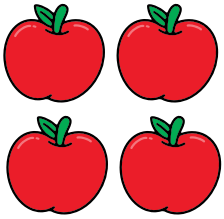

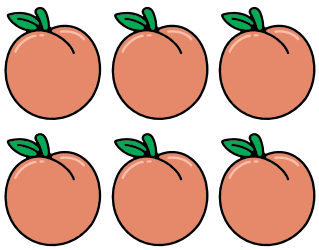

is more / less than

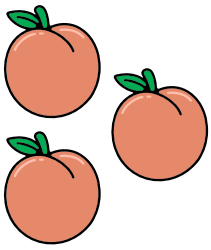

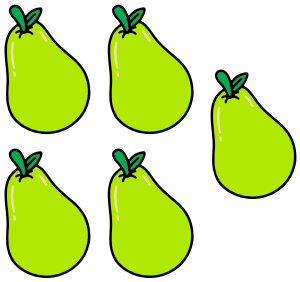

is more / less than

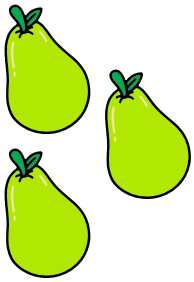

Name: _____

More or Less

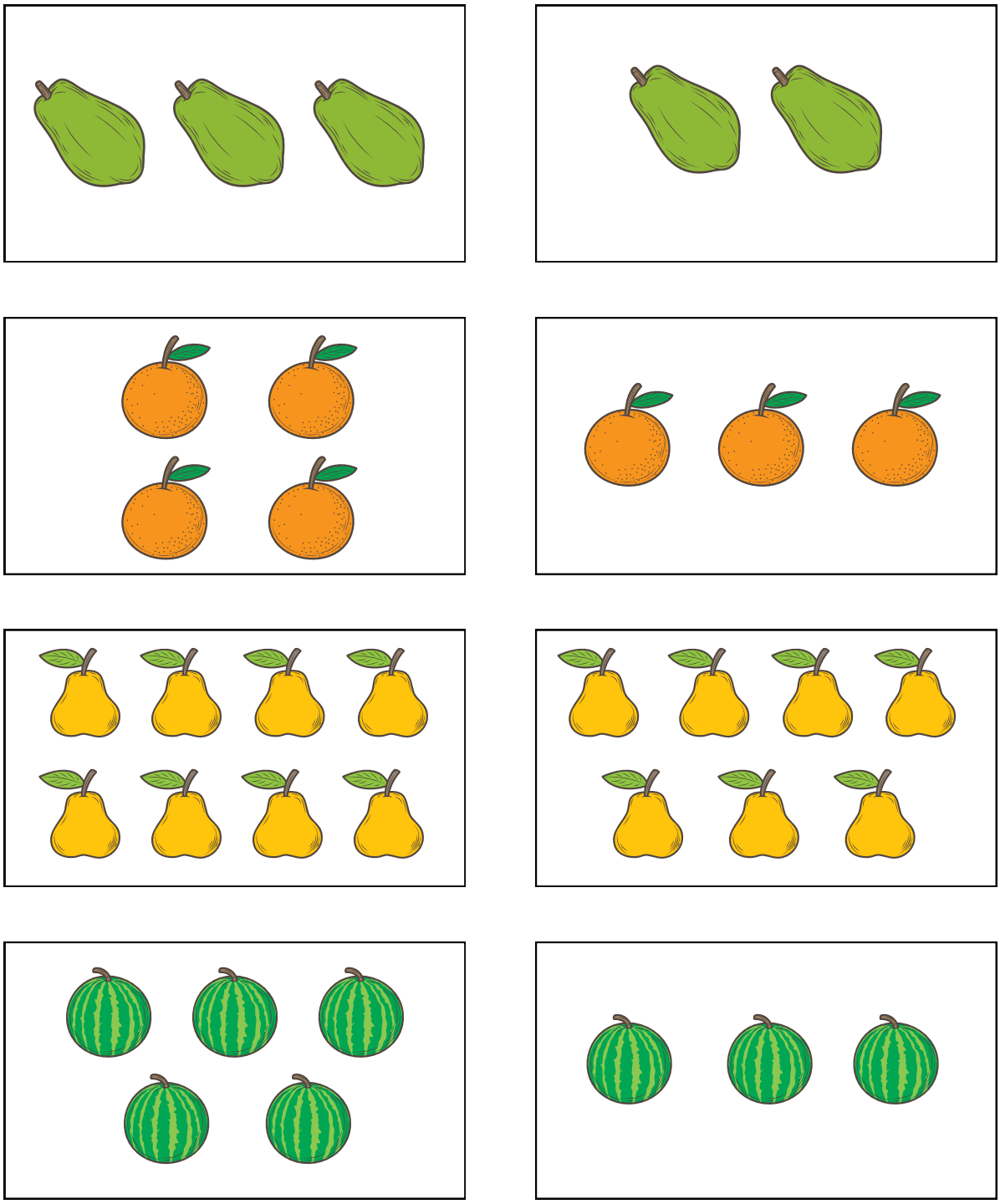

Circle the group which has more number of objects.

WHICH IS MORE?

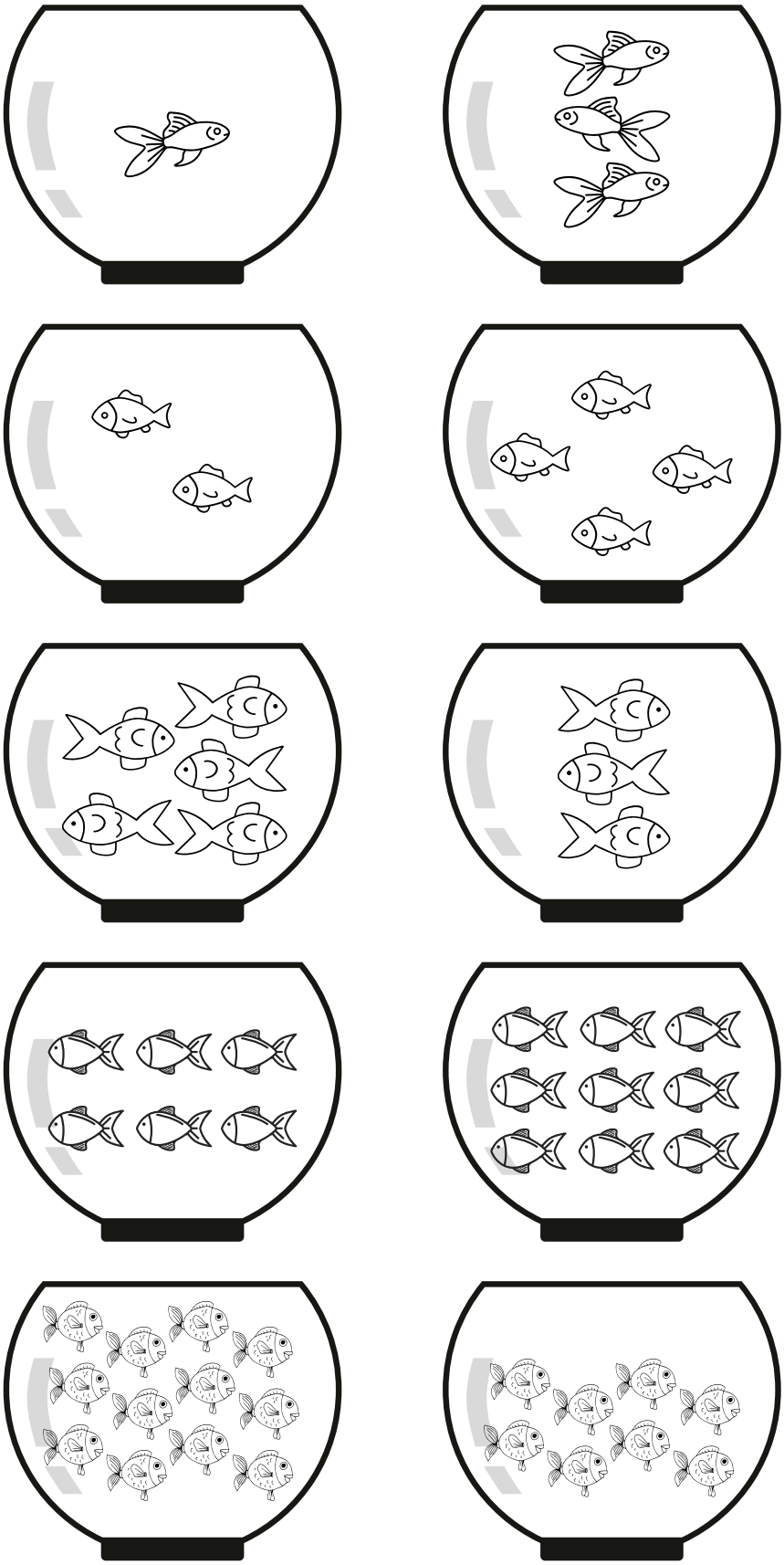

Put a check mark (✓) on the bowl with more fish.