KINDERGARTEN
ADDITION WORKSHEETS

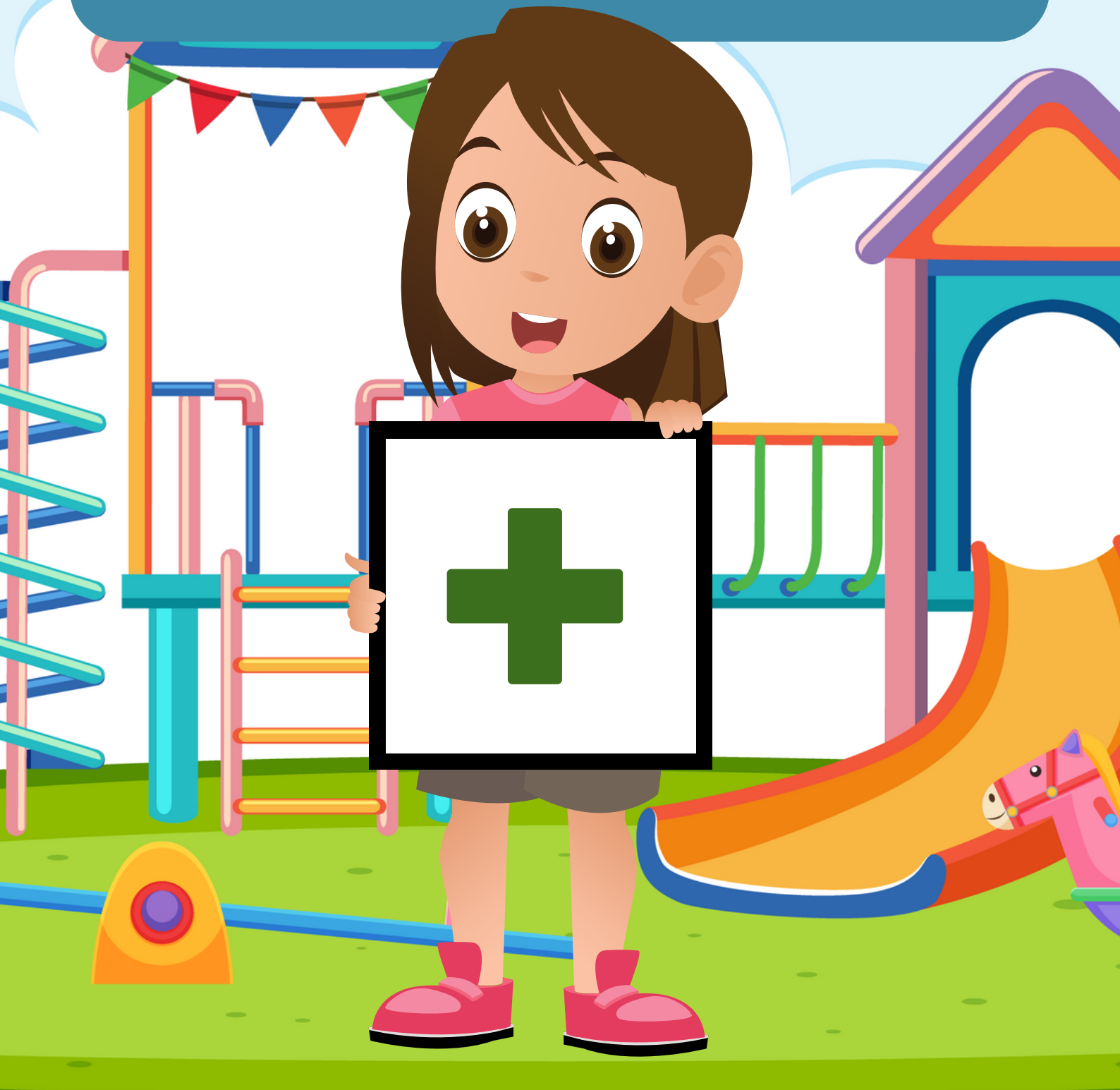

Name _____ Date _____

ADDITION TO 5

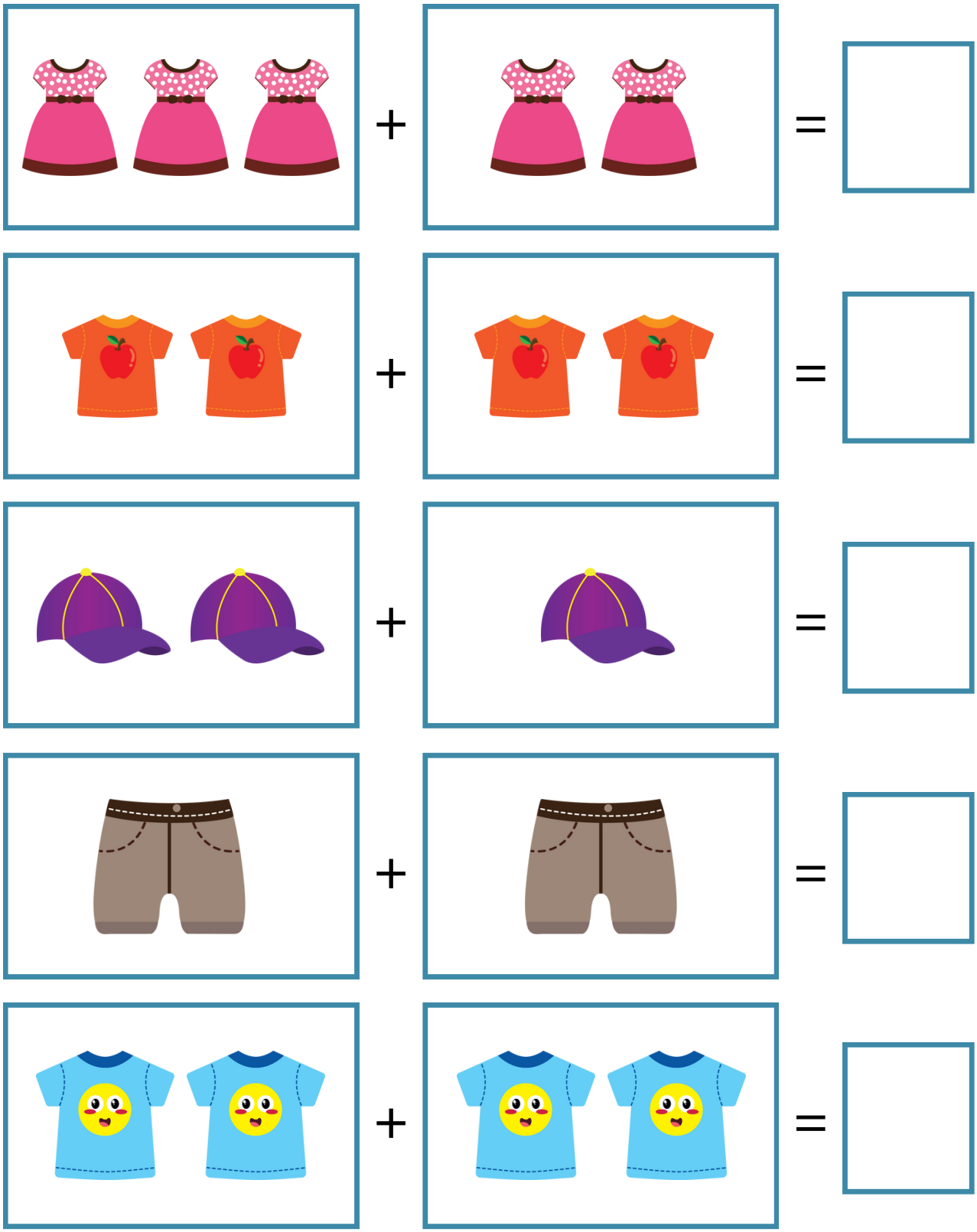

Count the pictures. Add and write the correct sum in the box.

Name _____ Date _____

ADDITION TO 5

Count the pictures. Add and write the correct sum in the box.

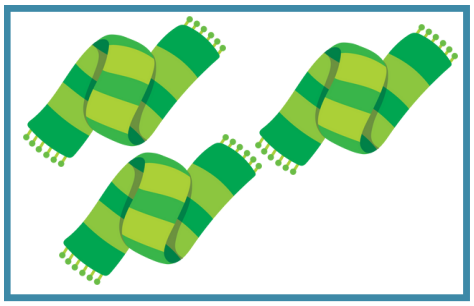
+
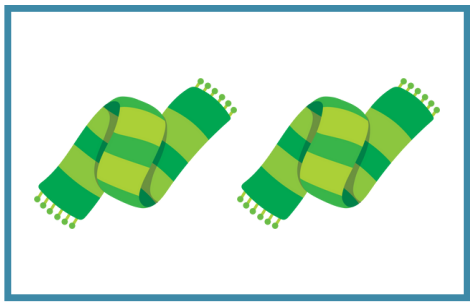
= ☐

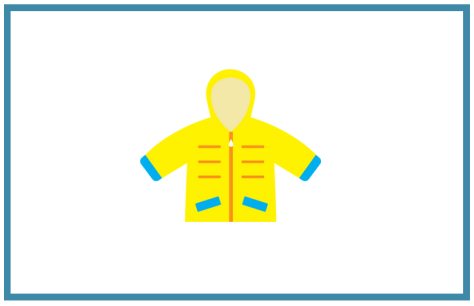
+
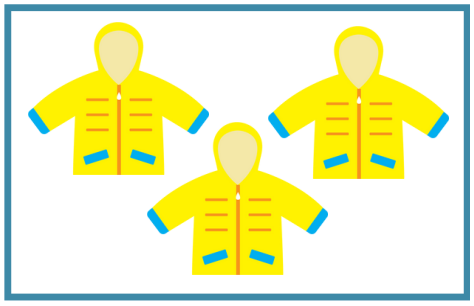
= ☐

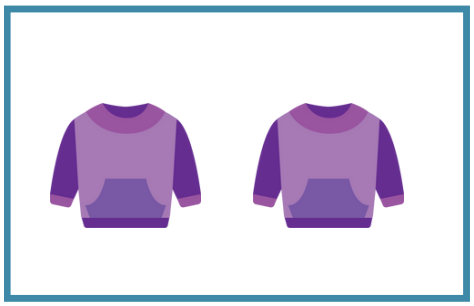
+
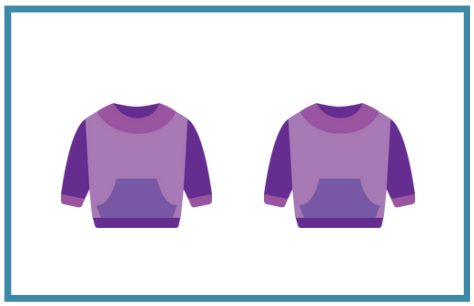
= ☐

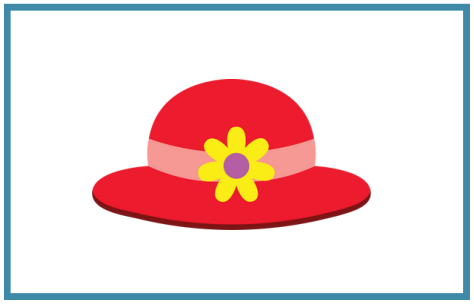
+
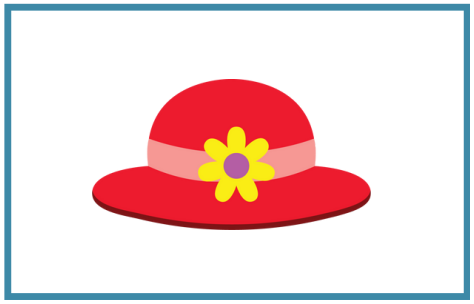
= ☐

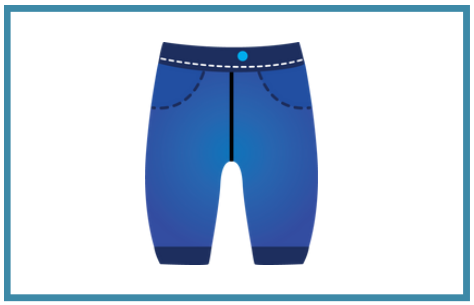
+
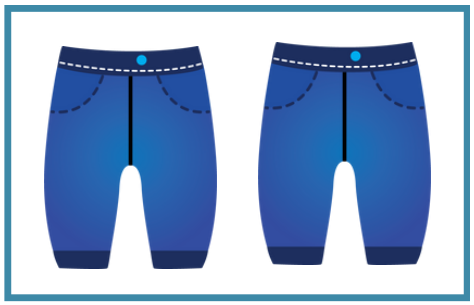
= ☐

Name _____ Date _____

ADDITION TO 5

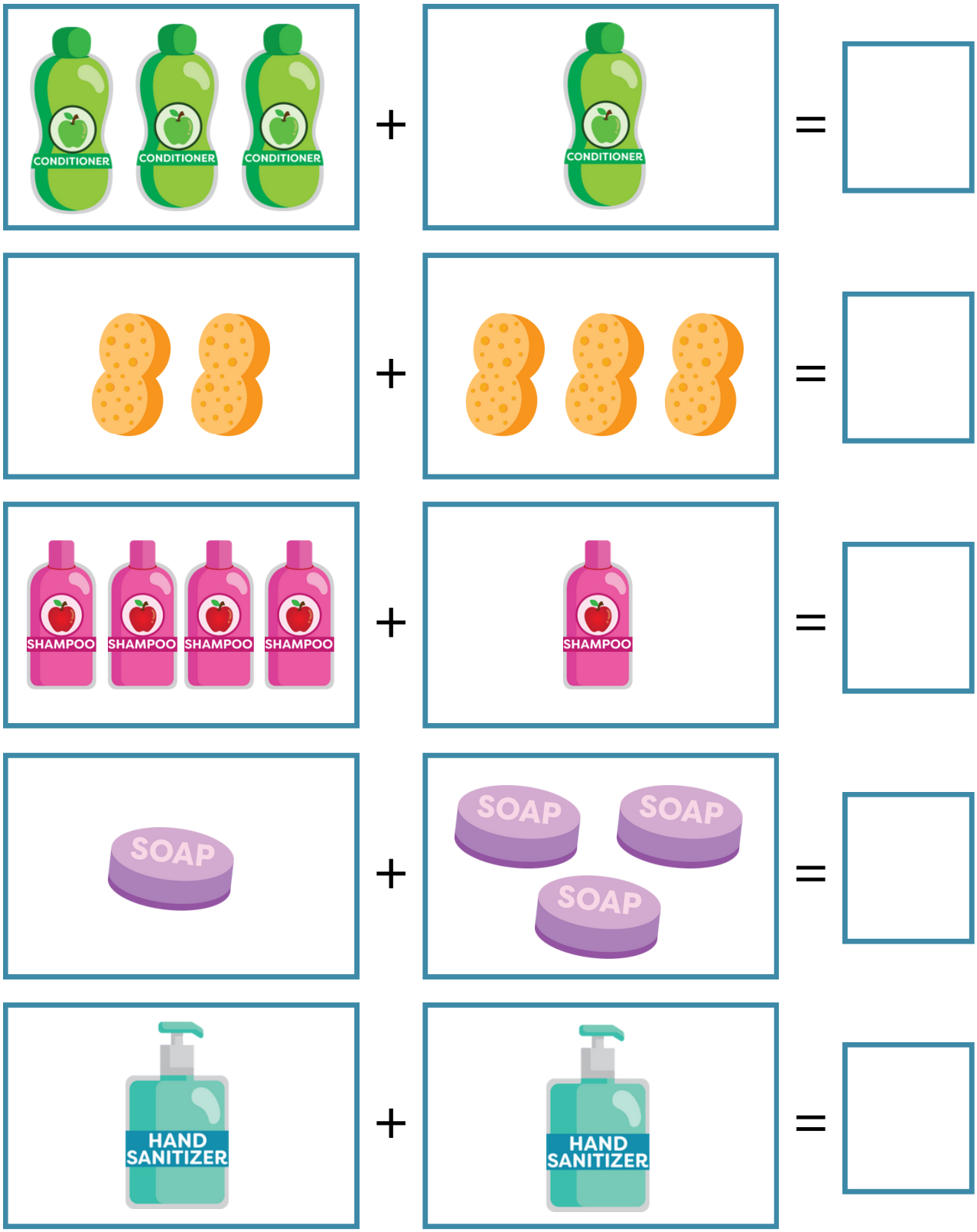

Count the pictures. Add and write the correct sum in the box.

Name _____ Date _____

ADDITION TO 5

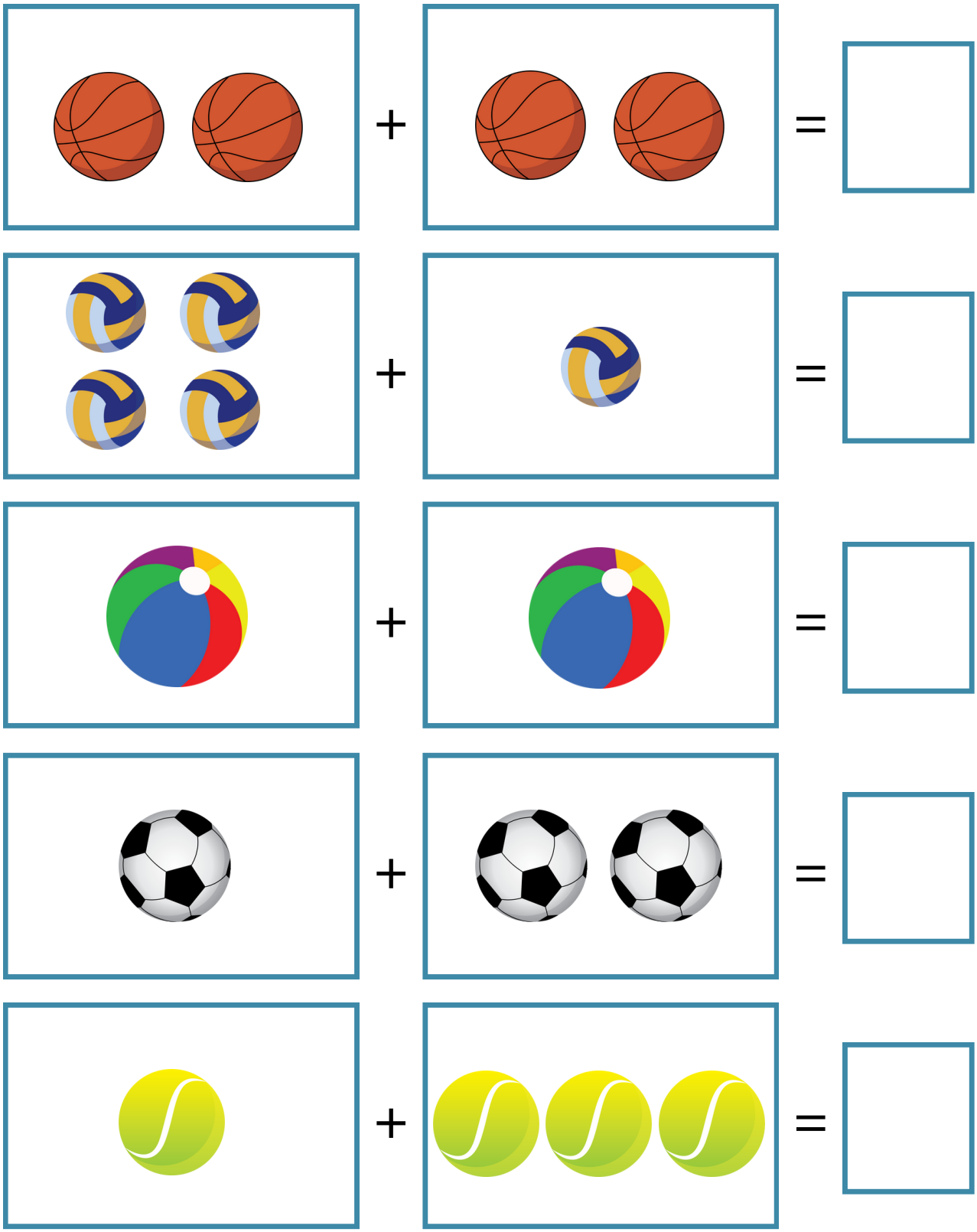

Count the pictures. Add and write the correct sum in the box.

Name _____ Date _____

ADDITION TO 5

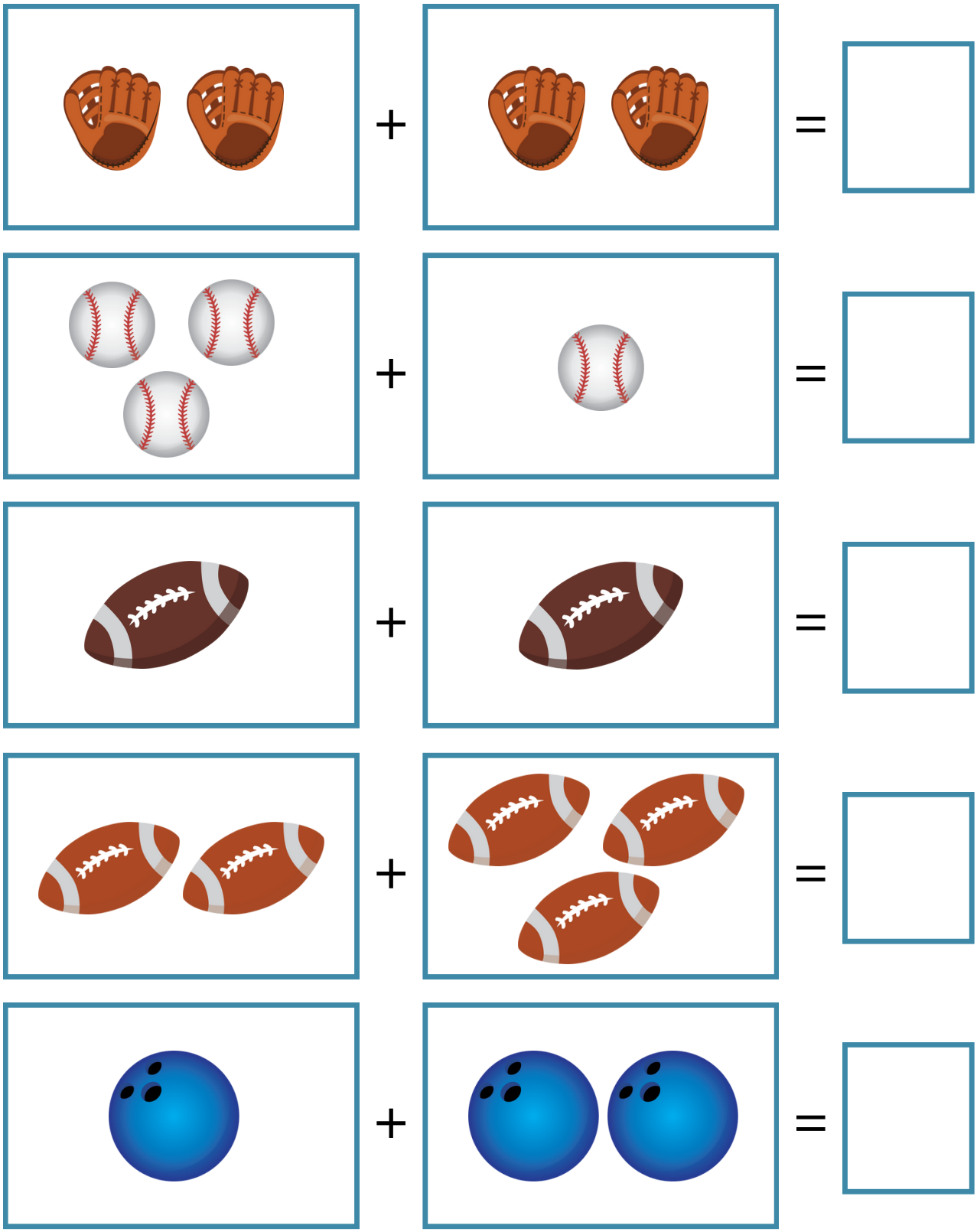

Count the pictures. Add and write the correct sum in the box.

Name _____ Date _____

ADDITION TO 10

Count the pictures. Add and write the correct sum in the box.

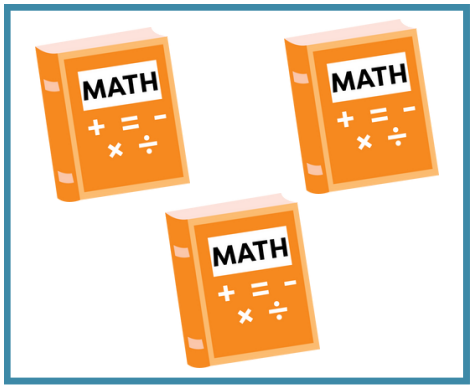

+

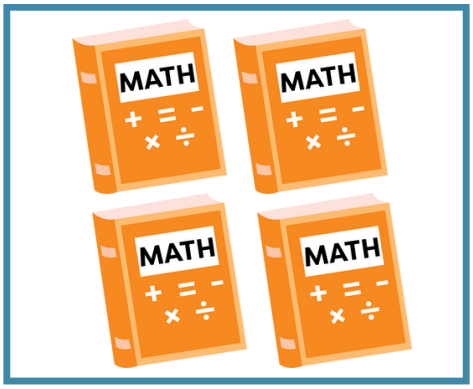

= ☐

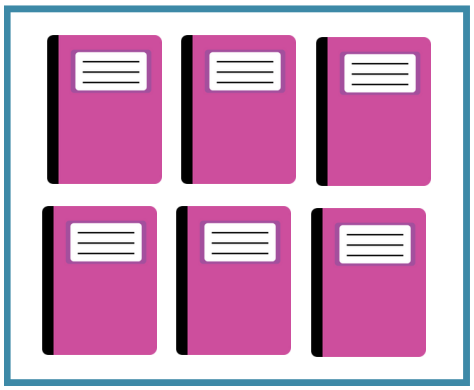

+

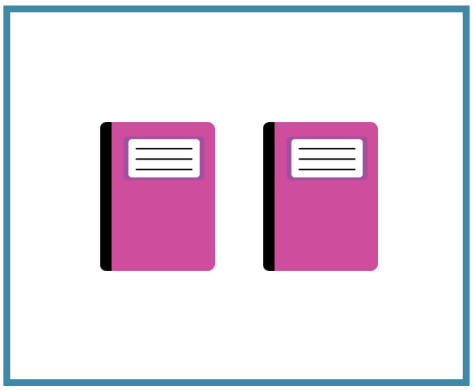

= ☐

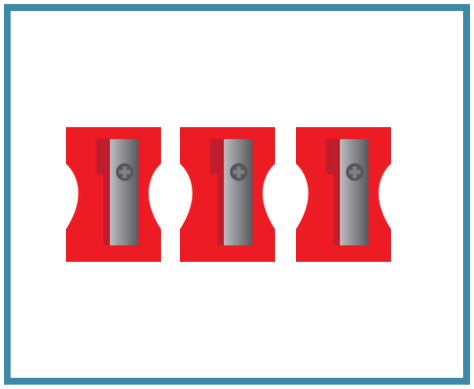

+

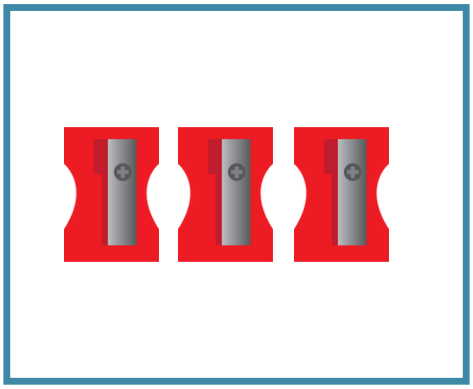

= ☐

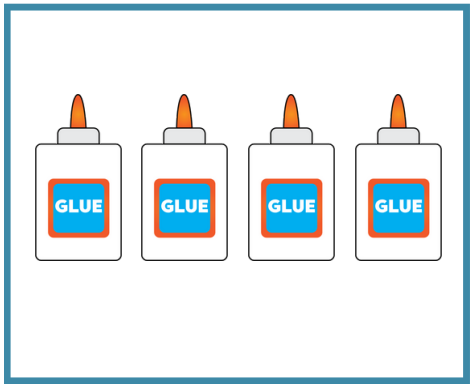

+

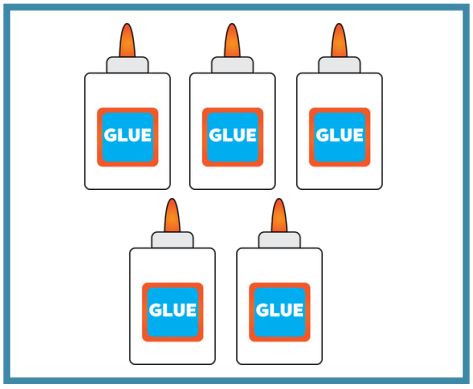

= ☐

Name _____ Date _____

ADDITION TO 10

Count the pictures. Add and write the correct sum in the box.

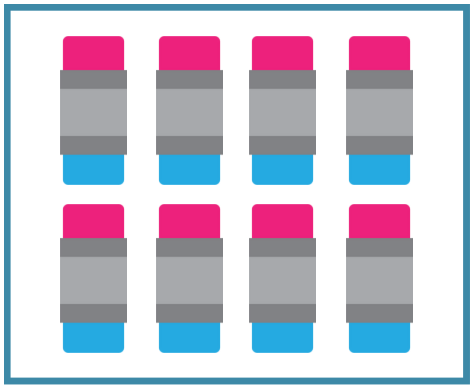

+

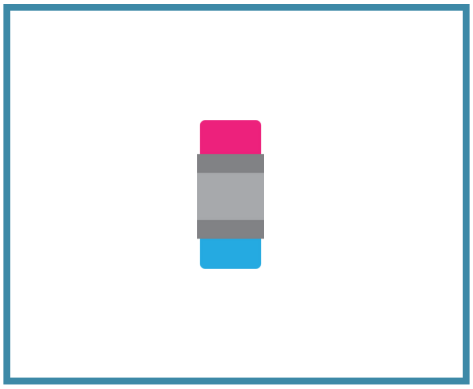

= ☐

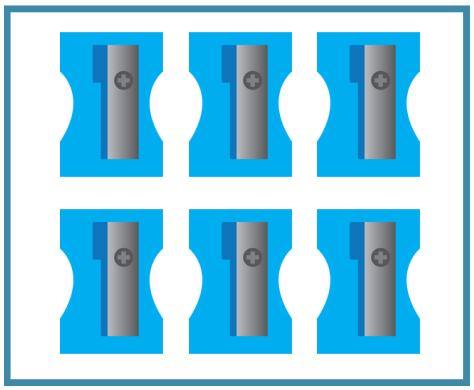

+

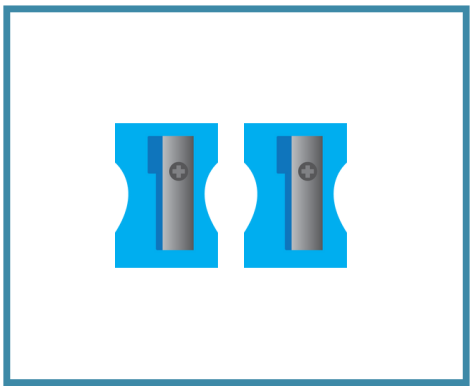

= ☐

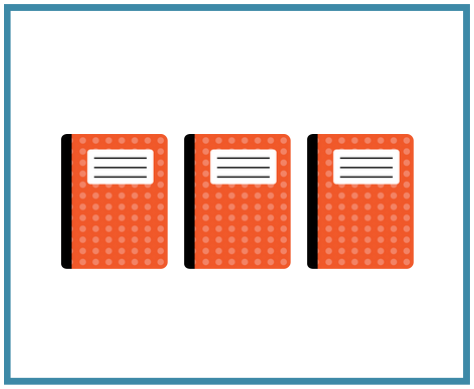

+

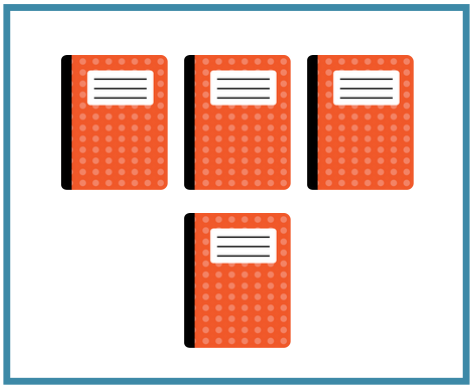

= ☐

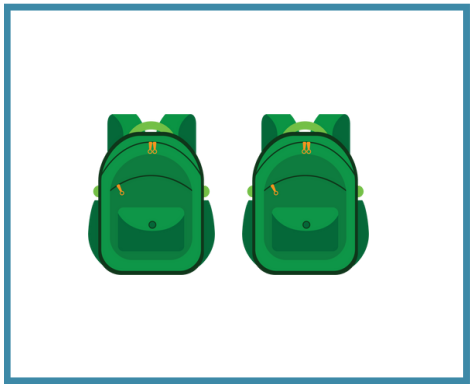

+

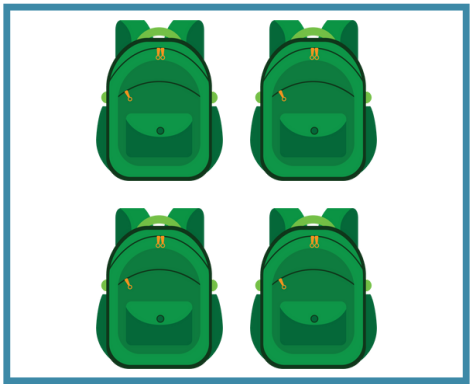

= ☐

Name _____ Date _____

ADDITION TO 10

Count the pictures. Add and write the correct sum in the box.

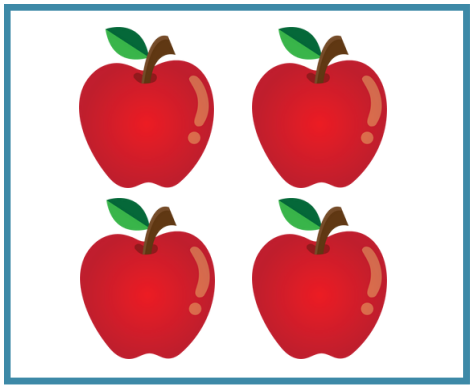

+

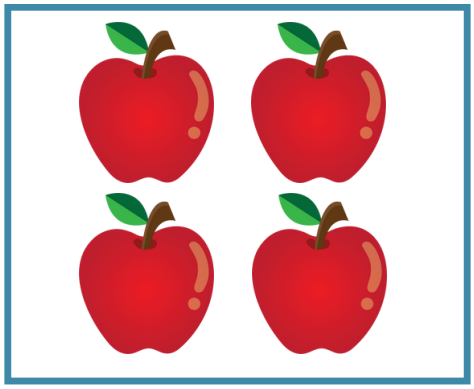

= ☐

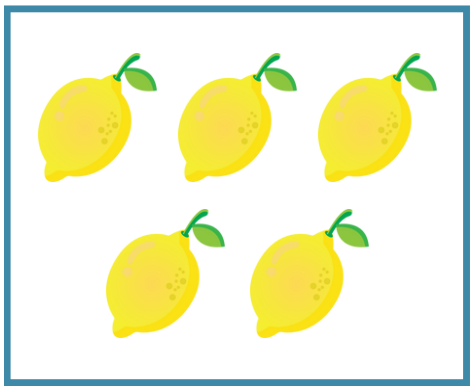

+

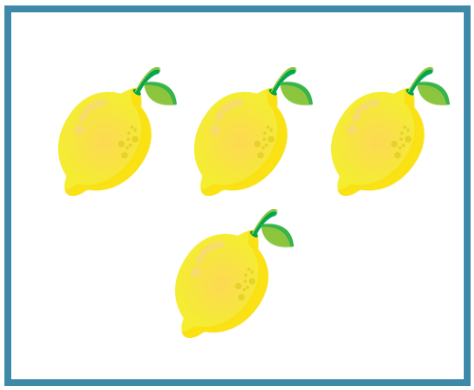

= ☐

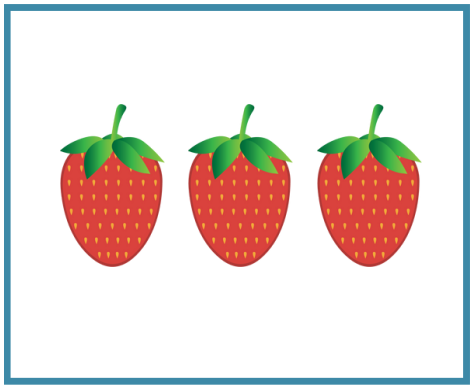

+

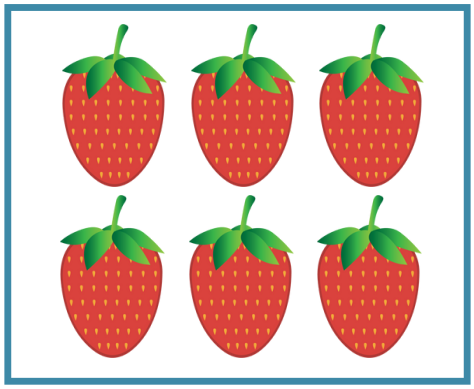

= ☐

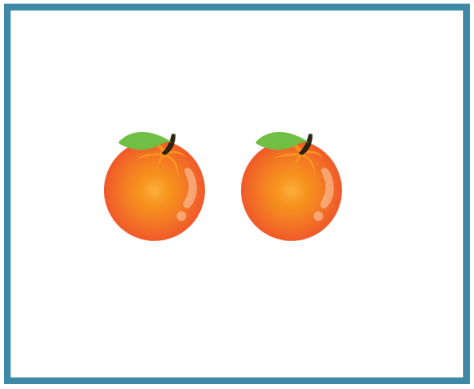

+

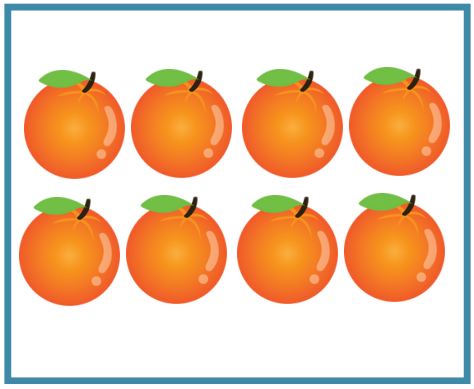

= ☐

Name _____ Date _____

ADDITION TO 10

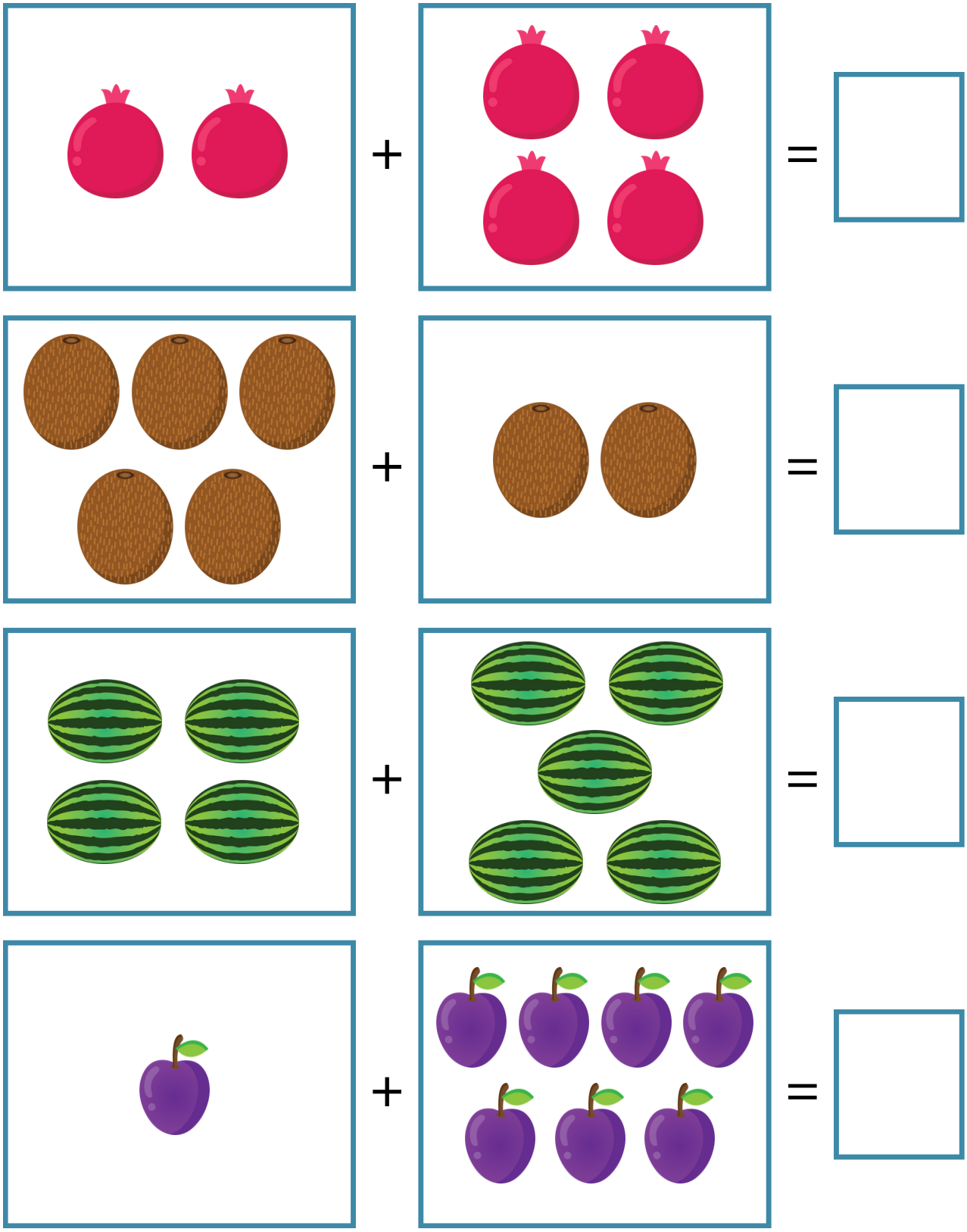

Count the pictures. Add and write the correct sum in the box.

Name _____ Date _____

ADDITION TO 10

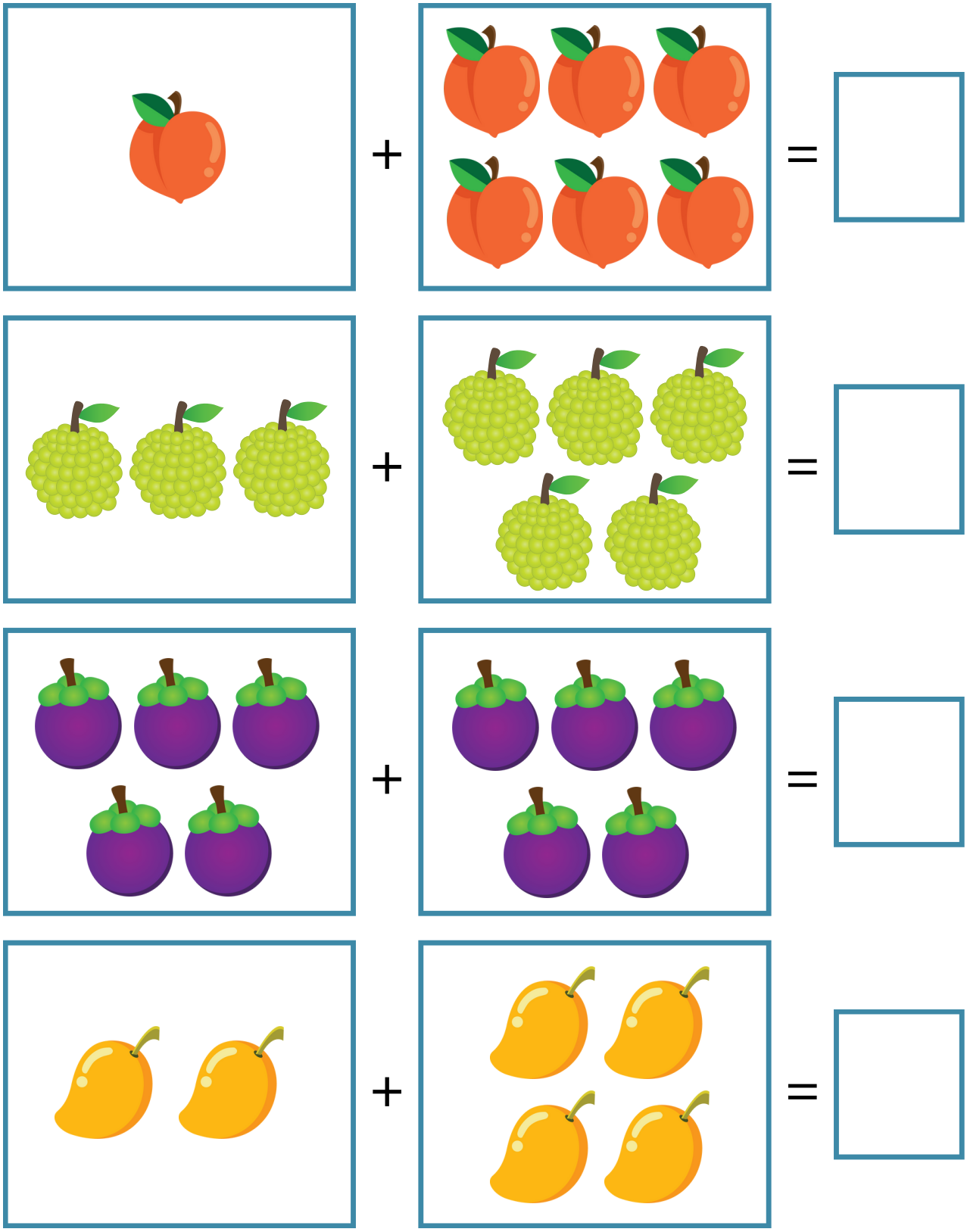

Count the pictures. Add and write the correct sum in the box.

Name _____ Date _____

ADDITION TO 15

Count the pictures. Add and write the correct sum in the box.

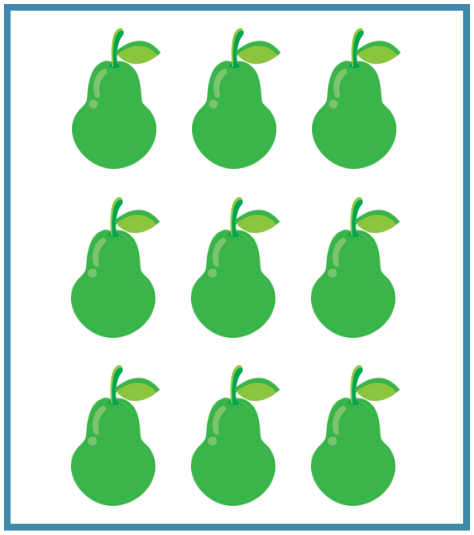

+

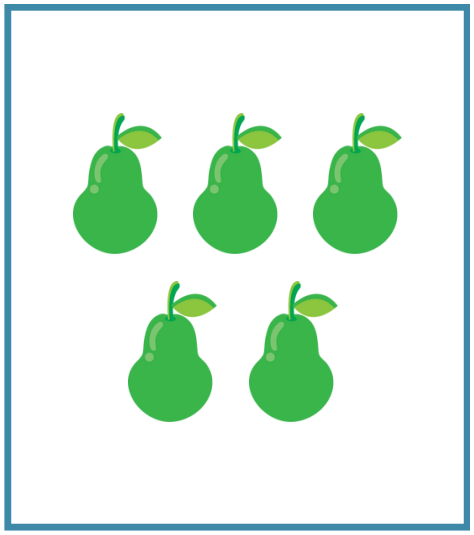

= ☐

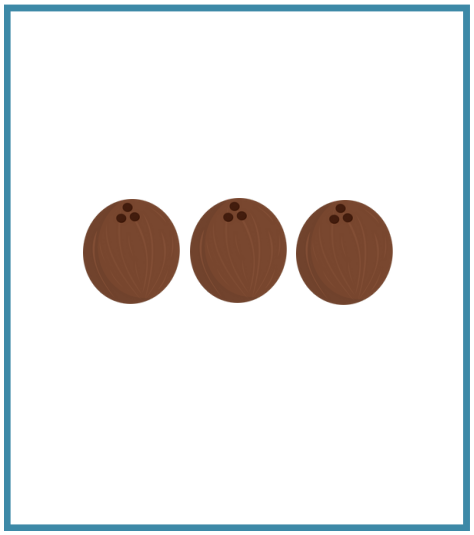

+

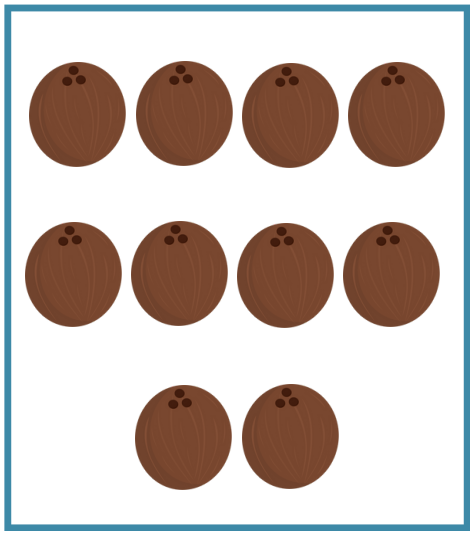

= ☐

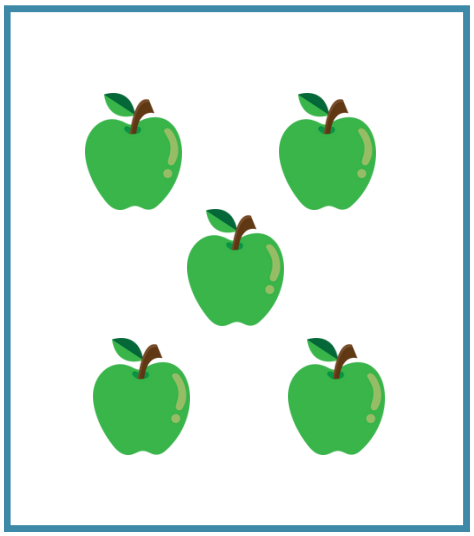

+

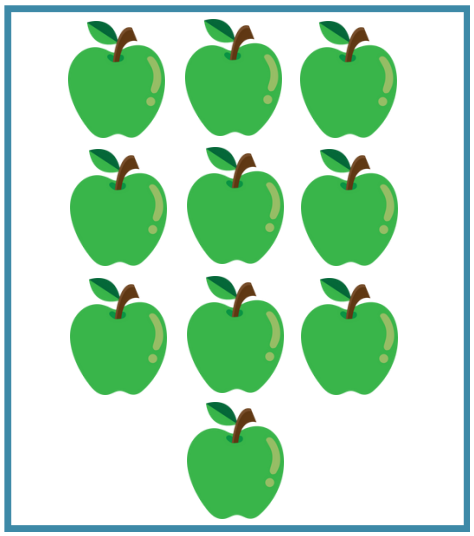

= ☐

Name _____ Date _____

ADDITION TO 15

Count the pictures. Add and write the correct sum in the box.

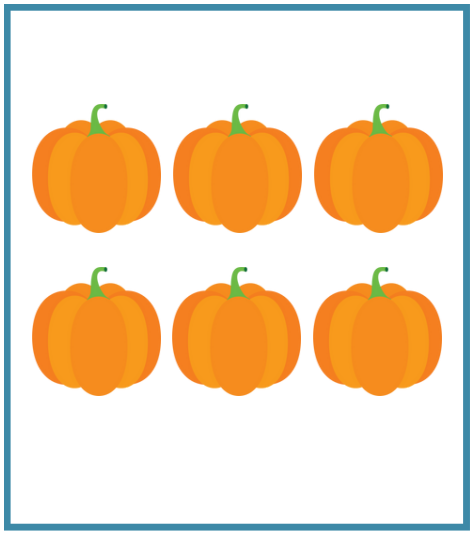

+

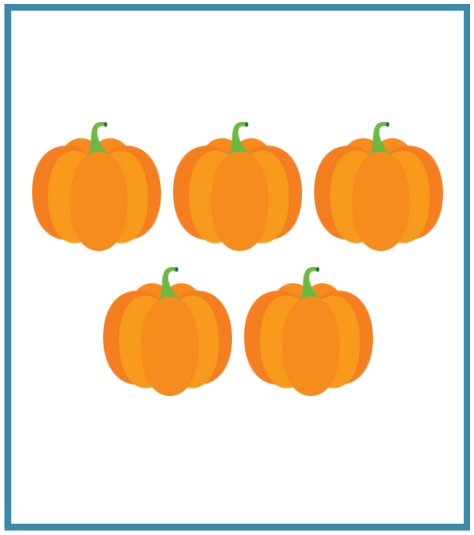

= ☐

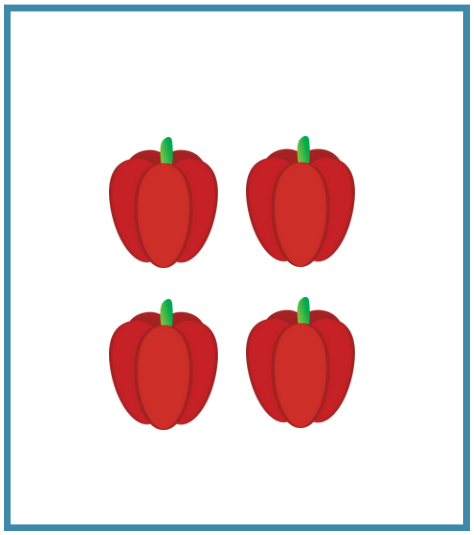

+

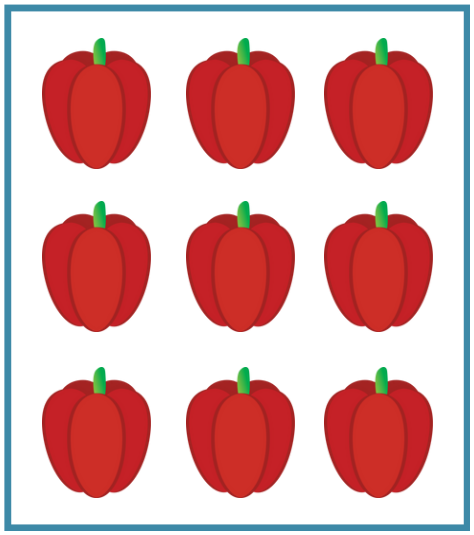

= ☐

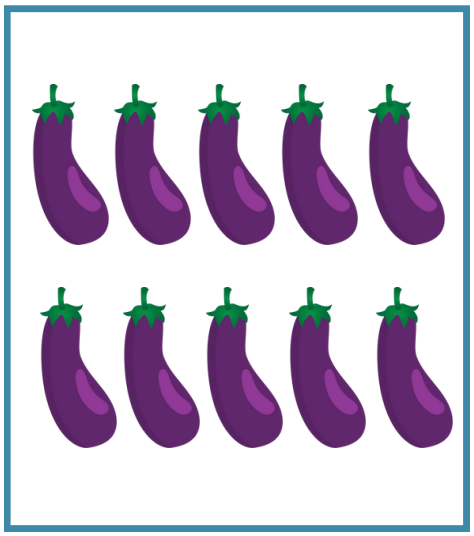

+

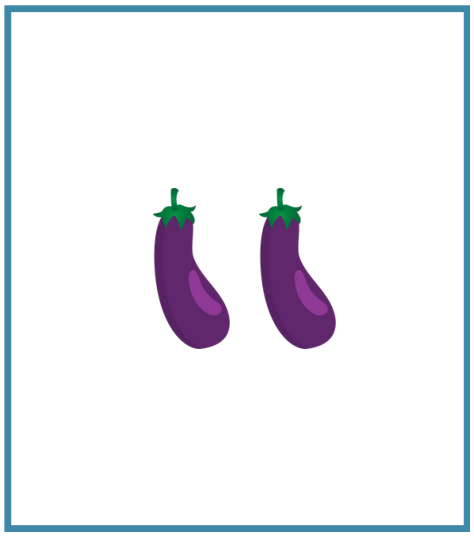

= ☐

Name _____ Date _____

ADDITION TO 15

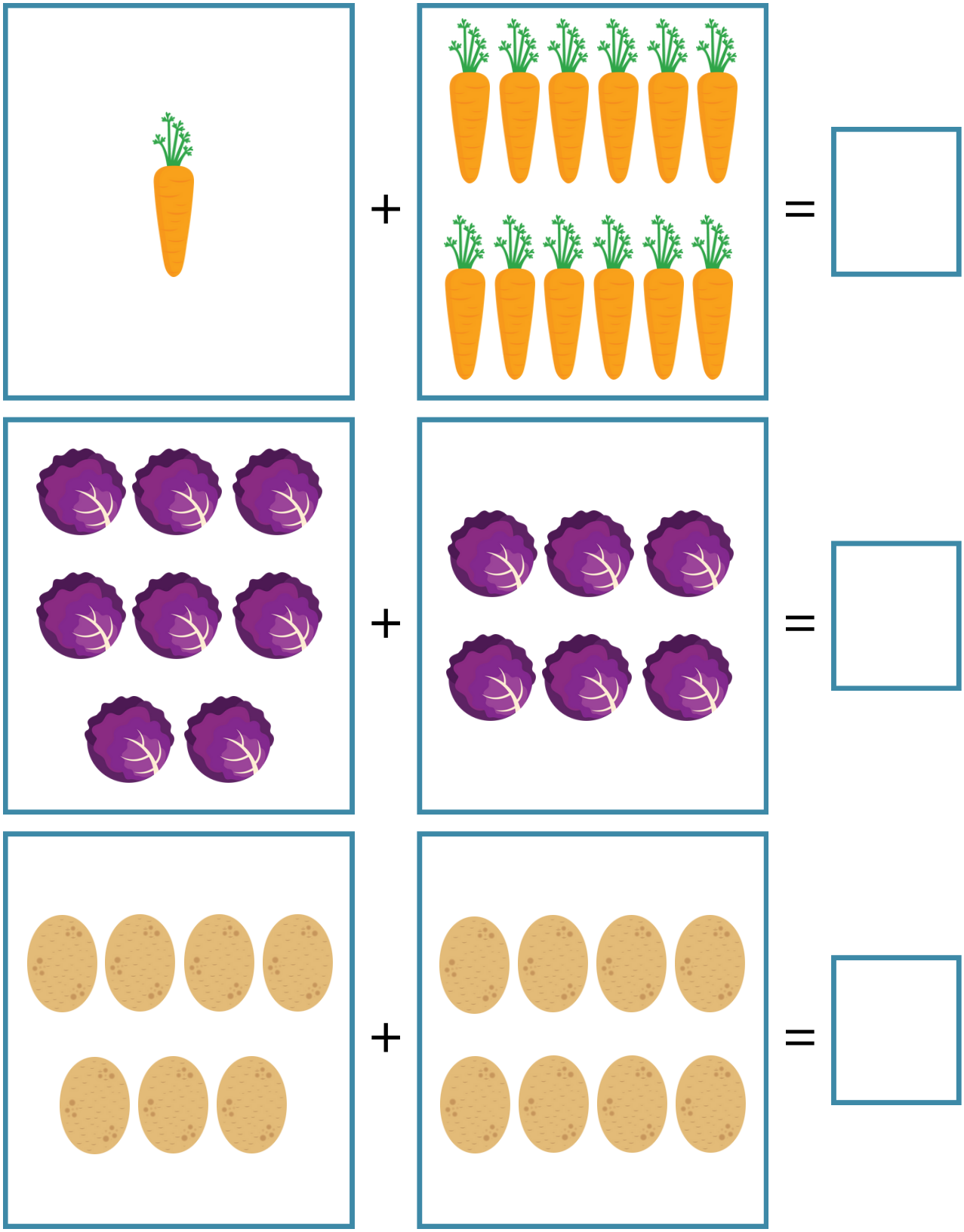

Count the pictures. Add and write the correct sum in the box.

Name _____ Date _____

ADDITION TO 15

Count the pictures. Add and write the correct sum in the box.

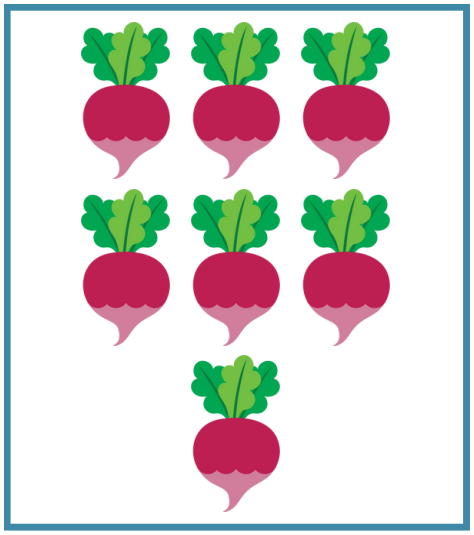

+

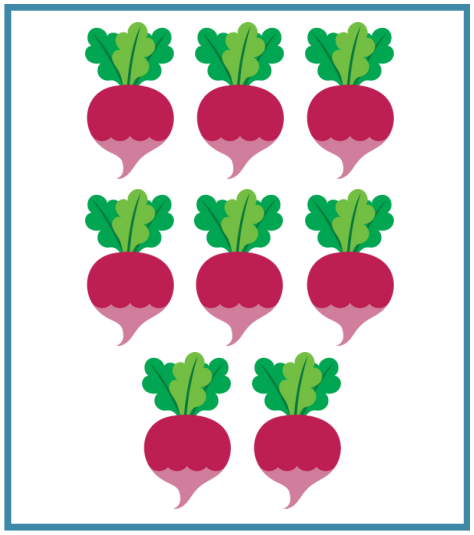

= ☐

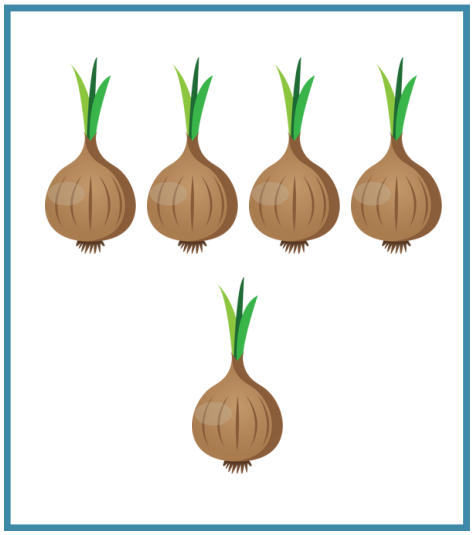

+

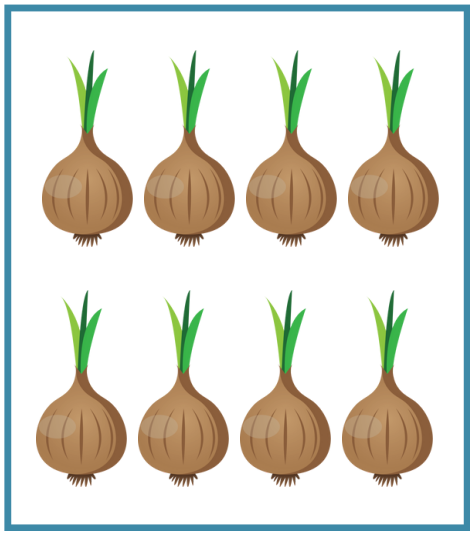

= ☐

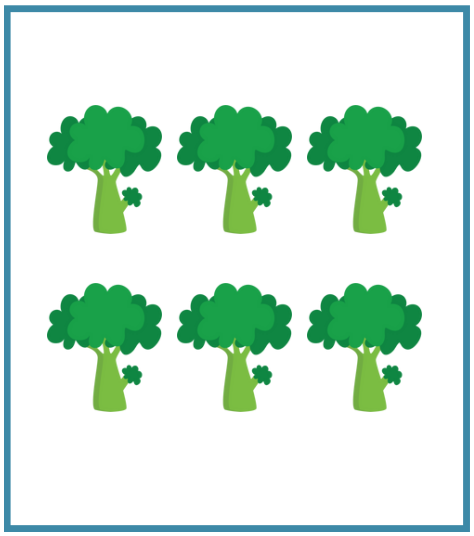

+

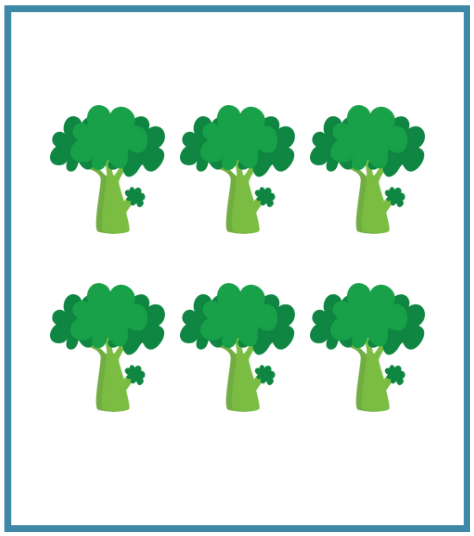

= ☐

Name _____ Date _____

ADDITION TO 15

Count the pictures. Add and write the correct sum in the box.

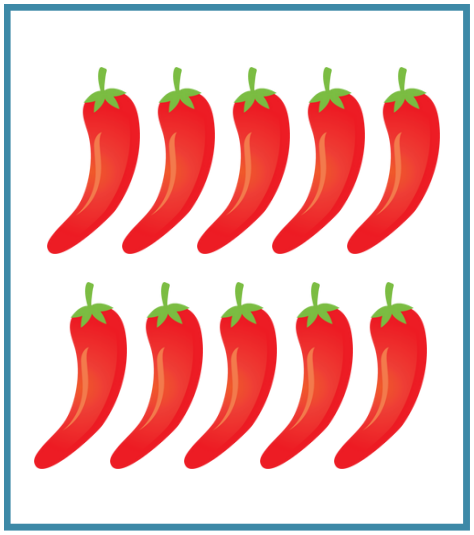

+

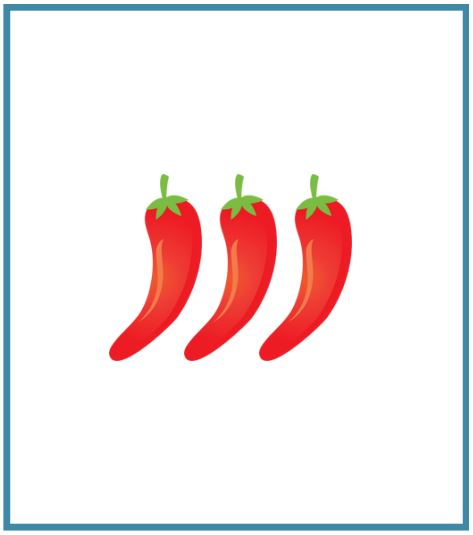

= ☐

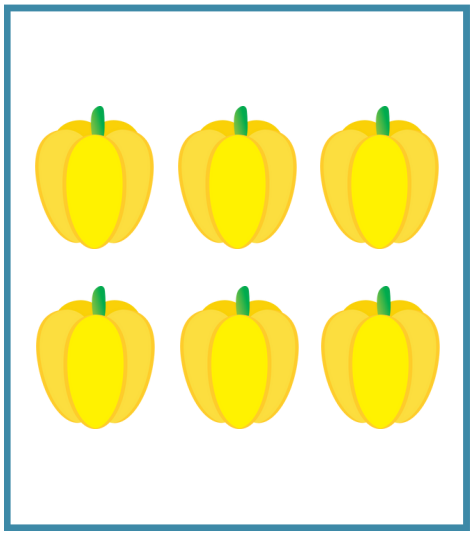

+

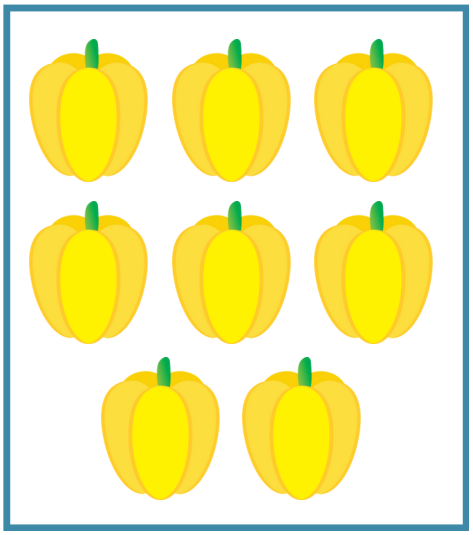

= ☐

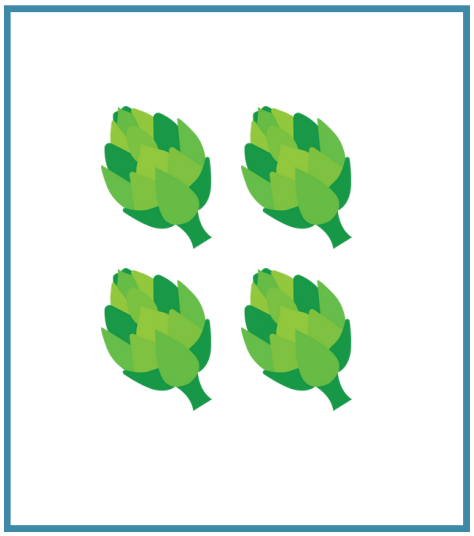

+

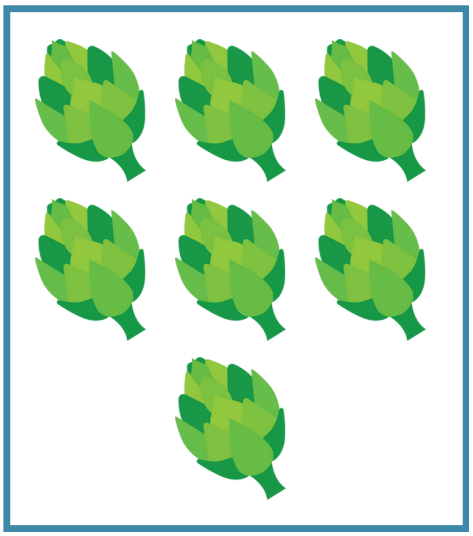

= ☐

Name _____ Date _____

ADDITION TO 20

Count the pictures. Add and write the correct sum in the box.

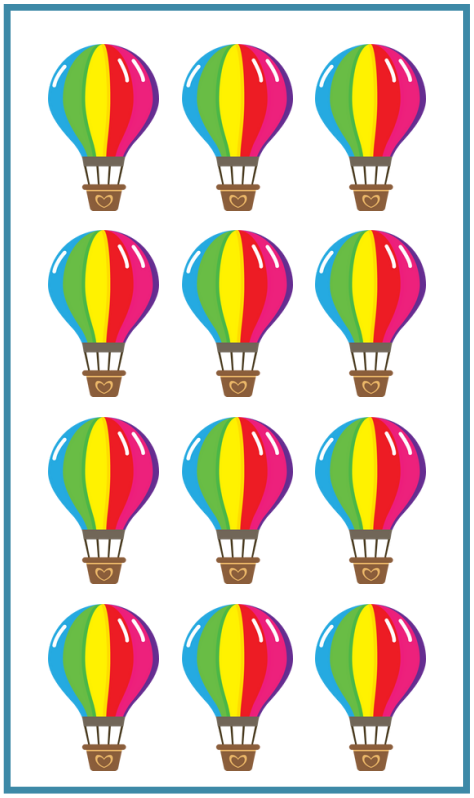

+

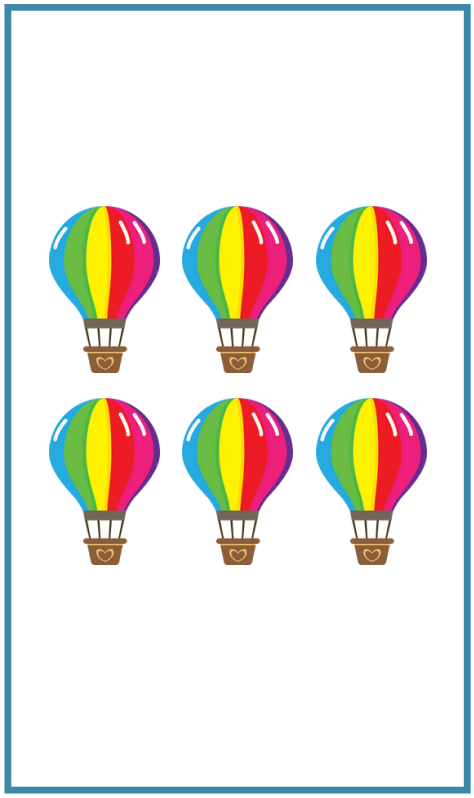

= ☐

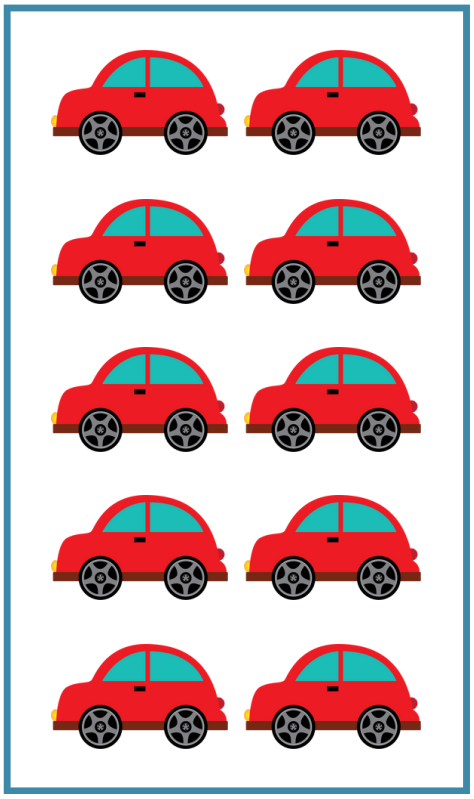

+

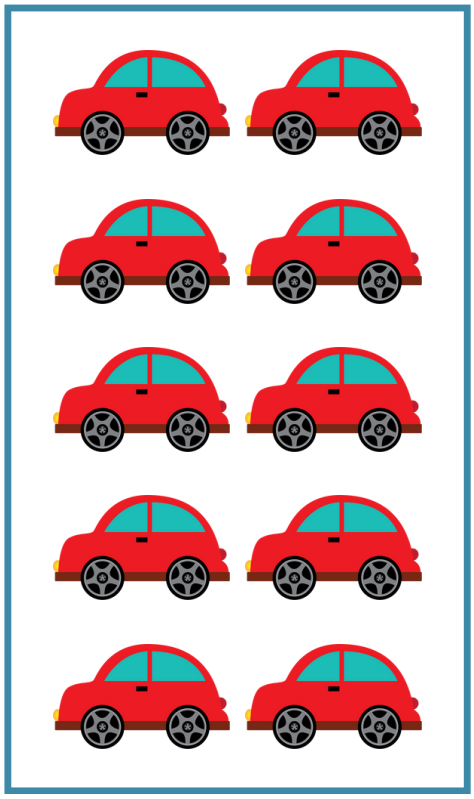

= ☐

Name _____ Date _____

ADDITION TO 20

Count the pictures. Add and write the correct sum in the box.

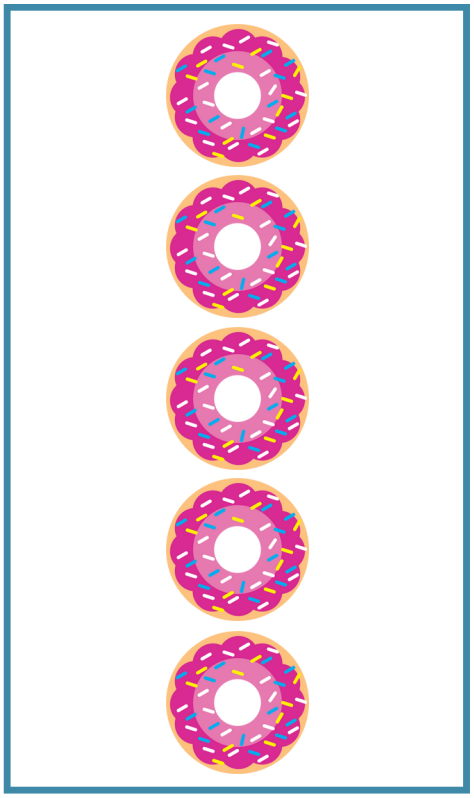

+

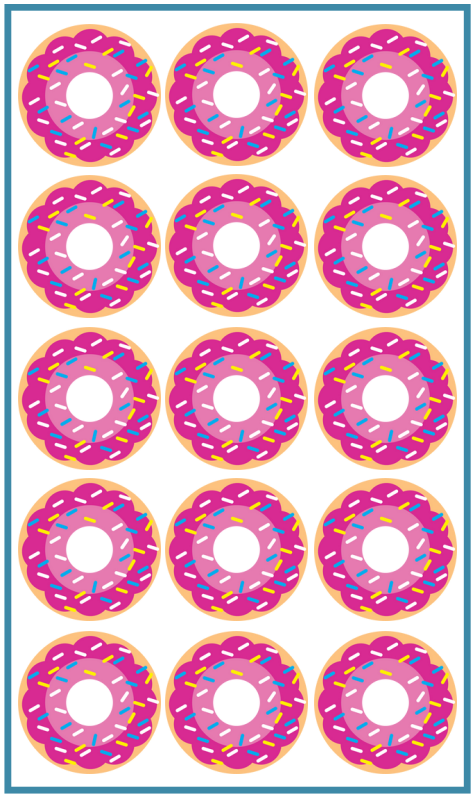

= ☐

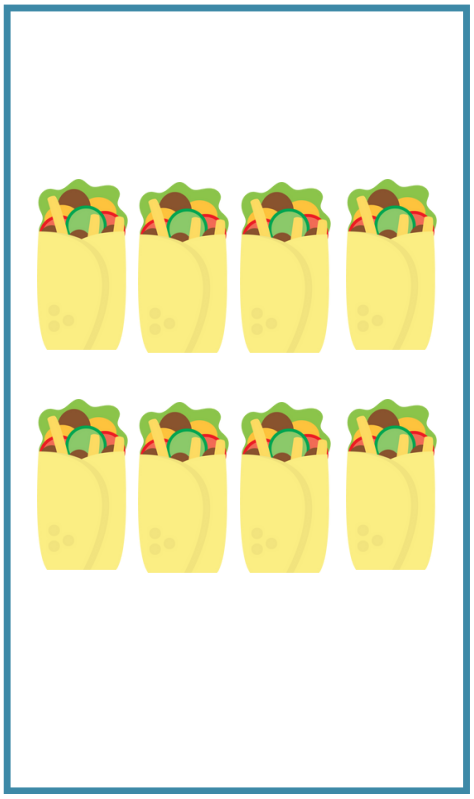

+

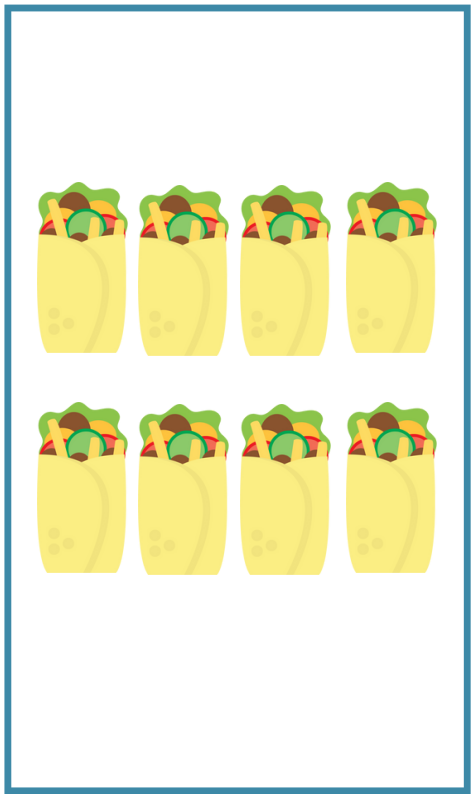

= ☐

Name _____ Date _____

ADDITION TO 20

Count the pictures. Add and write the correct sum in the box.

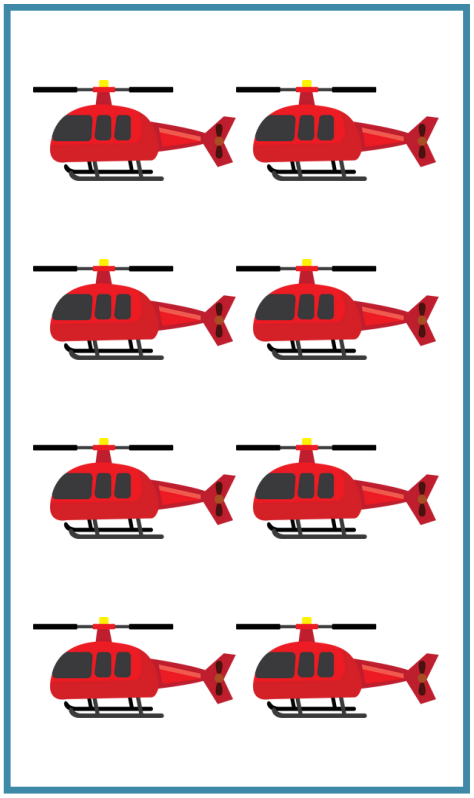

+

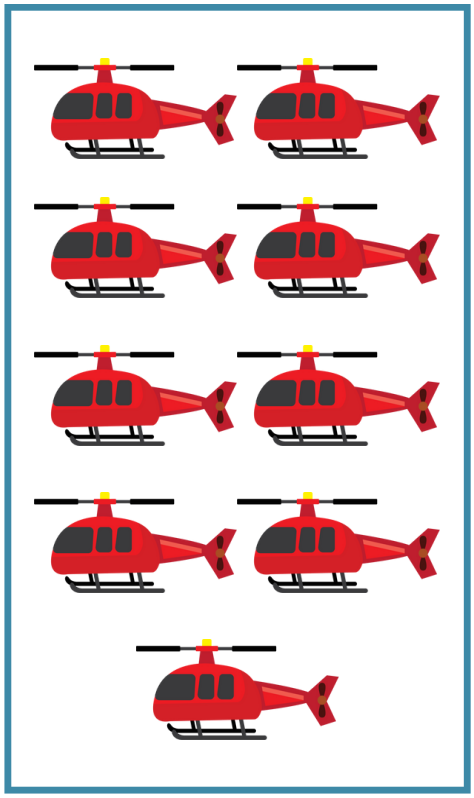

= ☐

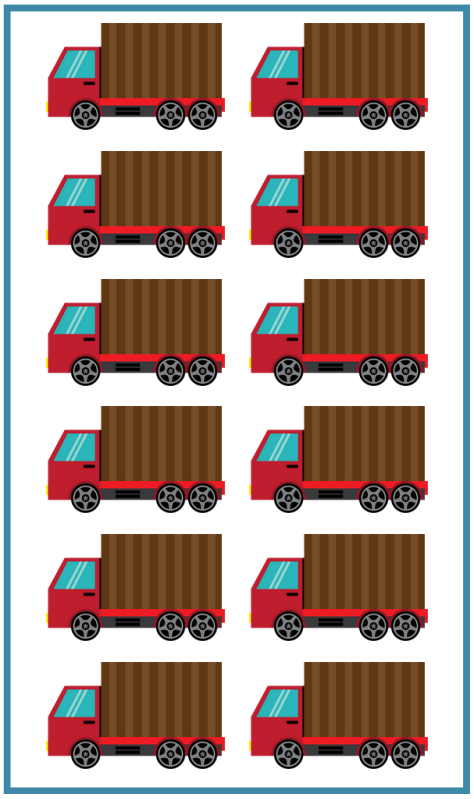

+

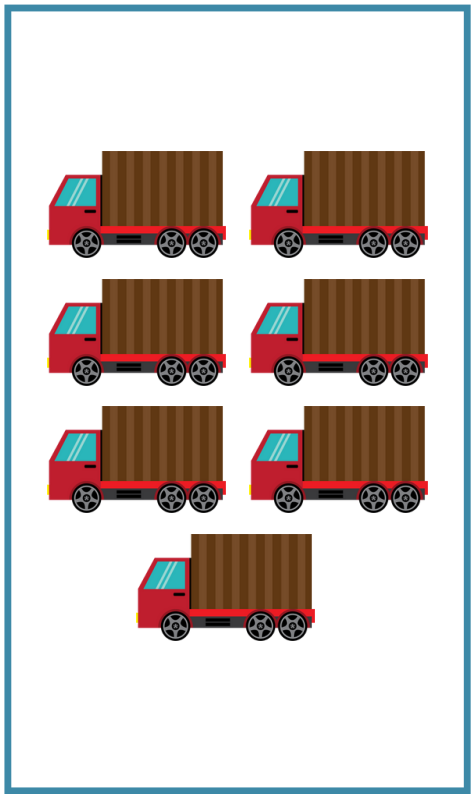

= ☐

Name _____ Date _____

ADDITION TO 20

Count the pictures. Add and write the correct sum in the box.

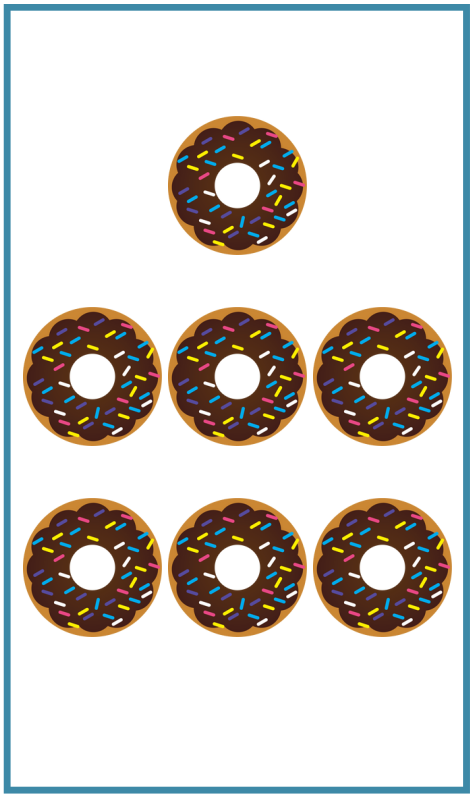

+

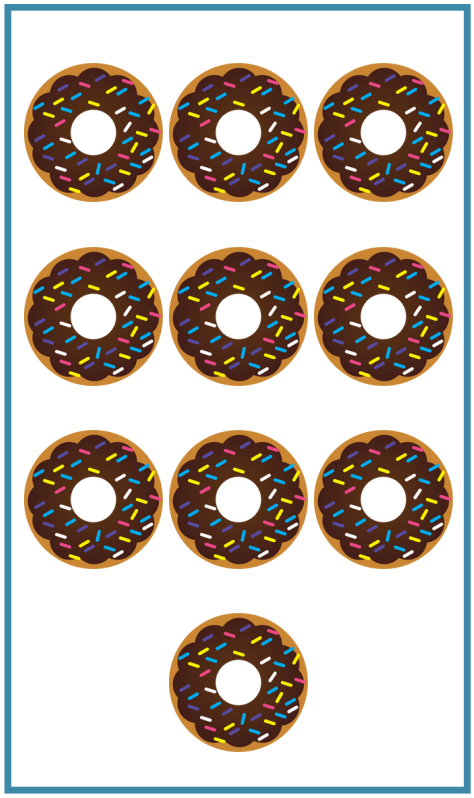

= ☐

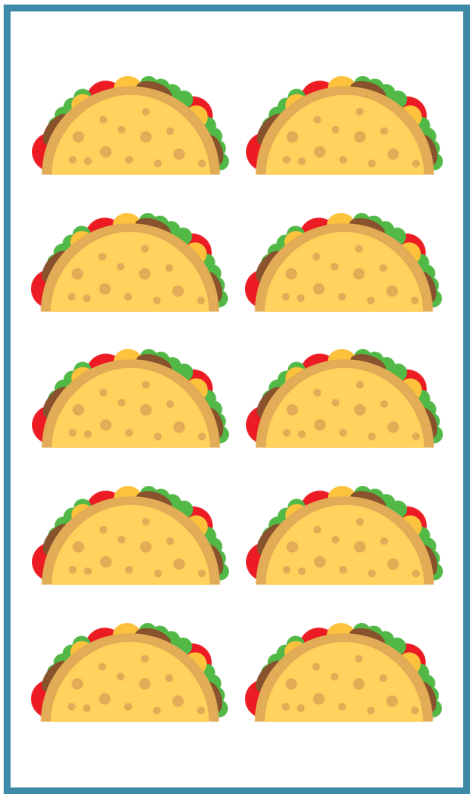

+

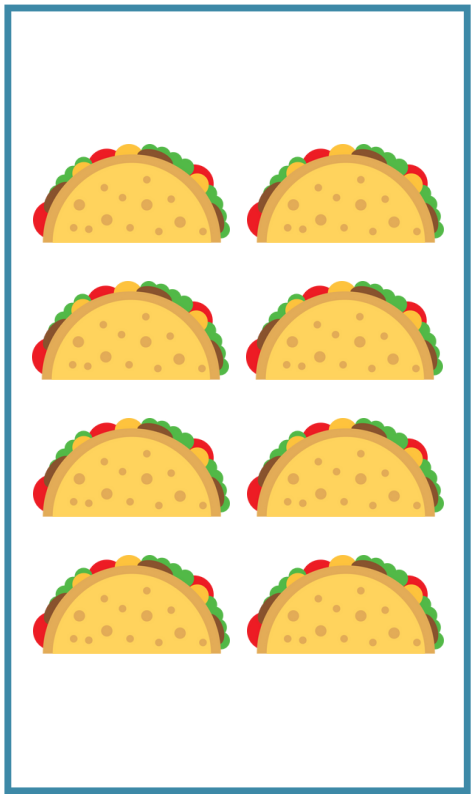

= ☐

Name _____ Date _____

ADDITION TO 20

Count the pictures. Add and write the correct sum in the box.

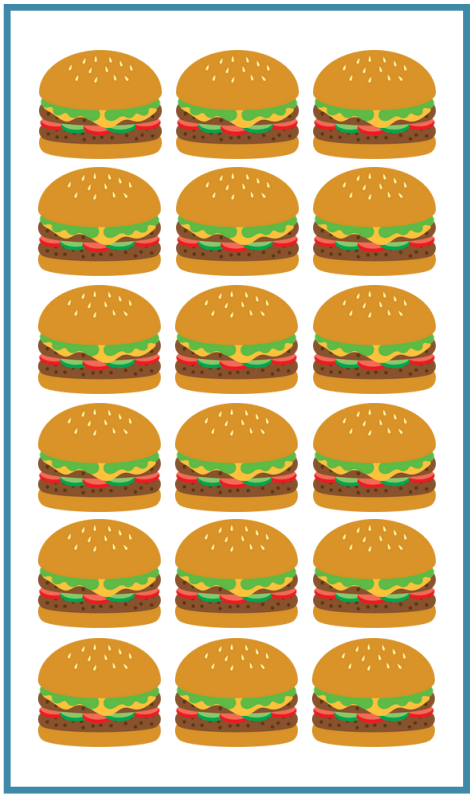

+

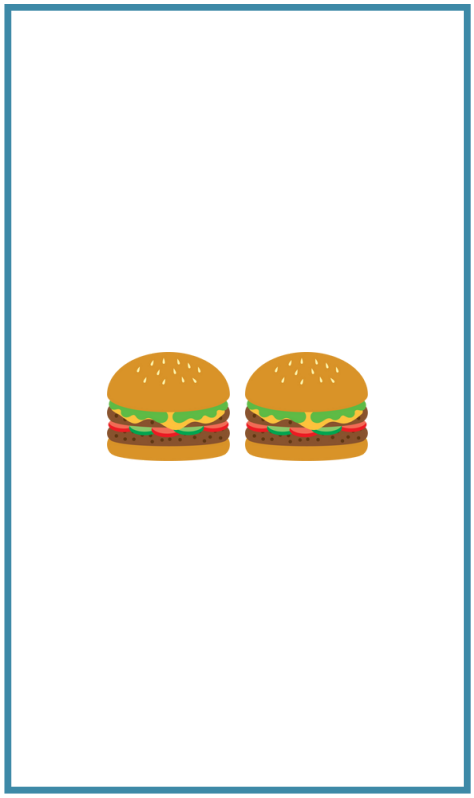

= ☐

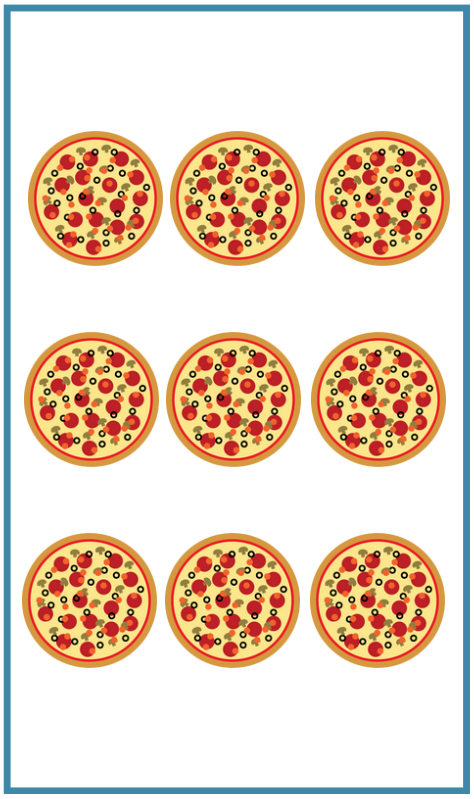

+

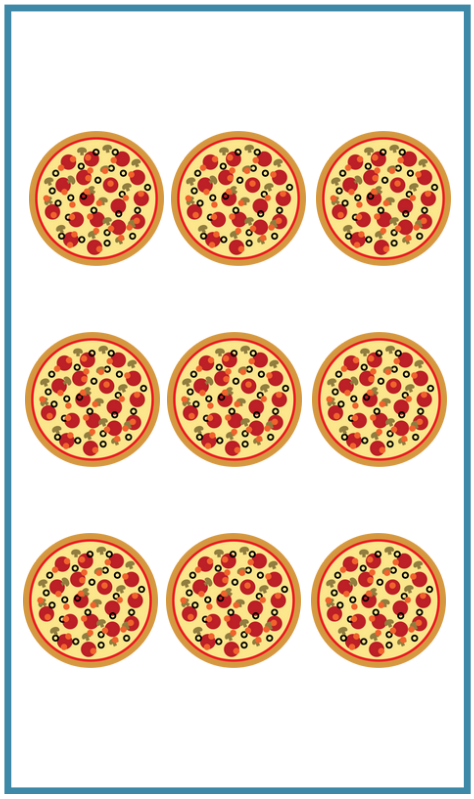

= ☐